ESCOLA VERA CRUZ

Nome: _____ Data: _____

Jardim II

MATEMÁTICA

- Pegue uma caixa de material estruturado: organize as peças nestas árvores.

P
3.3.80

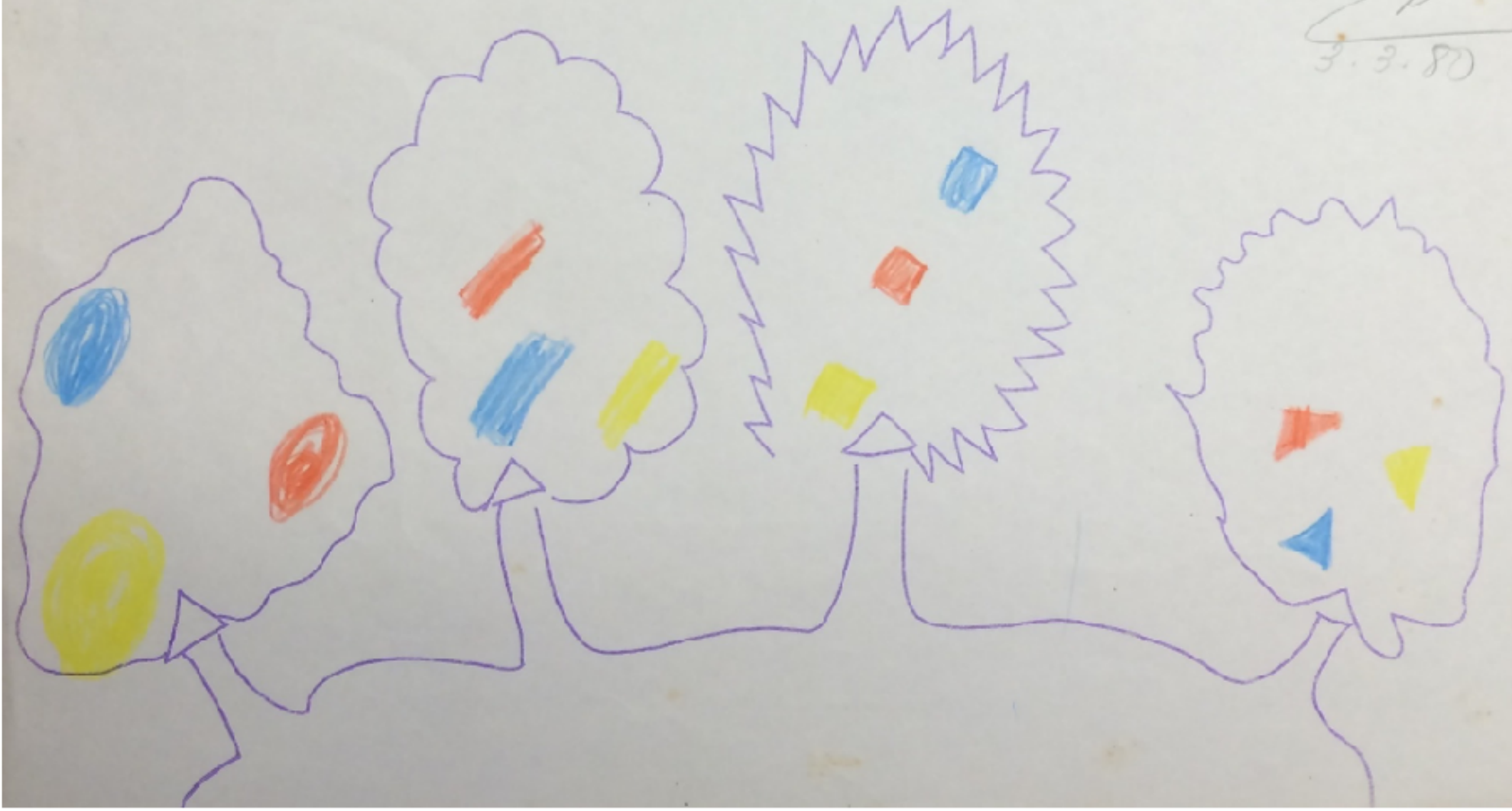

ESCOLA VERA CRUZ

NÍVEL I - 1980

MATEMÁTICA - 1ª SÉRIE

2 BL - DN - Ficha Amarela (Dienes)

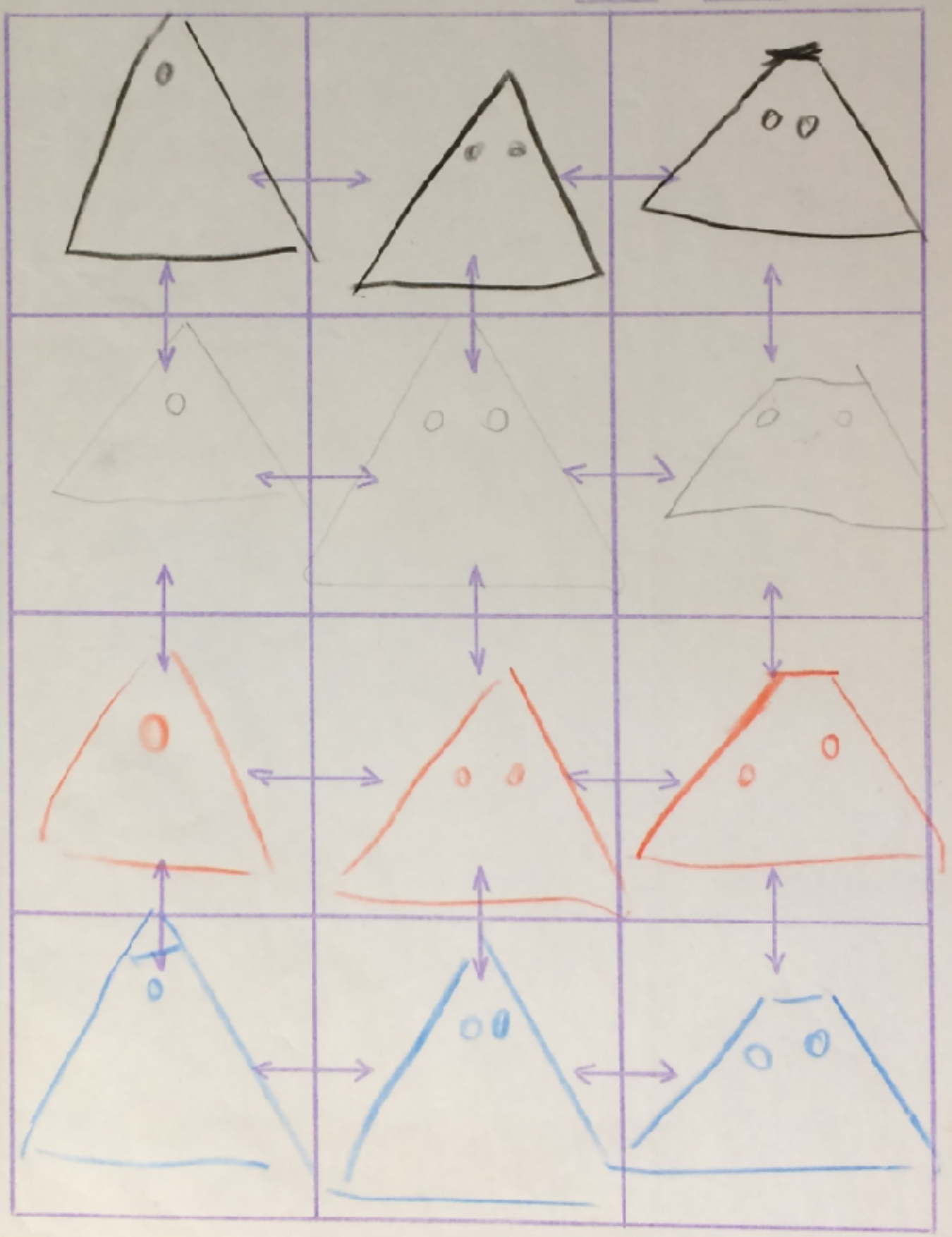

N 1

0 0 0 0 0

1 1 1 1 1

2 2 2 2 2

3 3 3 3 3

4 4 4 4 4

5 5 5 5 5

6 6 6 6 6

7 7 7 7 7

8 8 8 8 8

9 9 9 9 9

ESCOLA VERA CRUZ

NÍVEL I - 1980

1ª SÉRIE

MATEMÁTICA

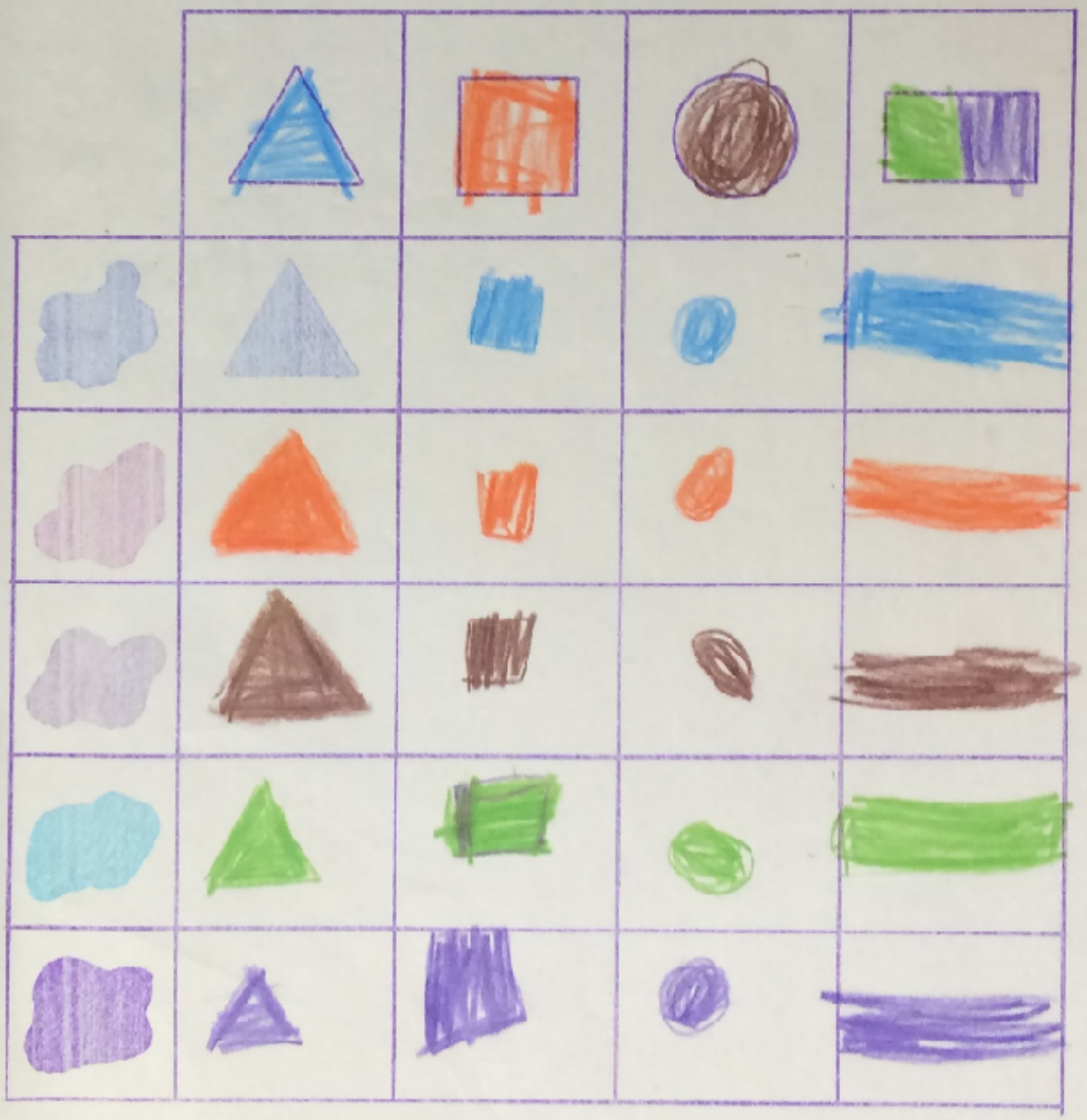

L	2	1	1

ESCOLA VERA CRUZ - NÍVEL I

MATEMÁTICA - 1980 - Pré e 1ª Série

P 15.4.80

NOME Marcuz:B:SANCHES DATA 14/4/80

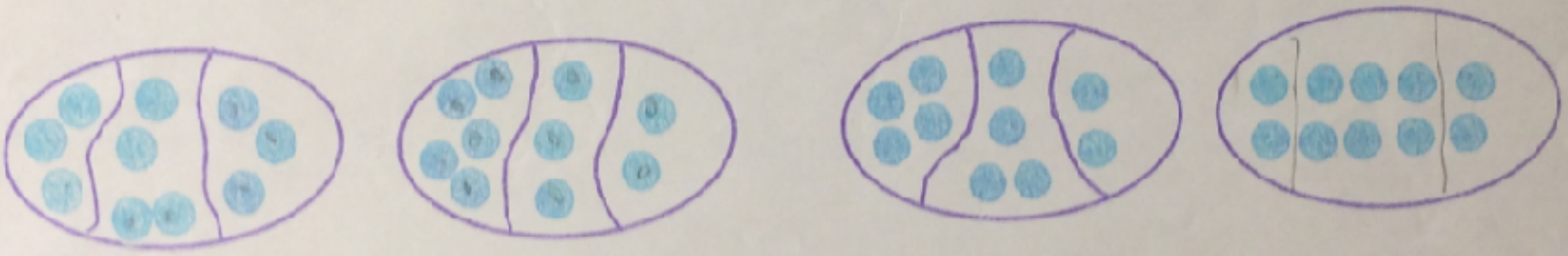

3 + 4 + 3 = 10 C

10

5 + 3 + 2 = 10 C

10

4 + 4 + 2 = 10 10 C

2 + 6 + 2 = 10 C

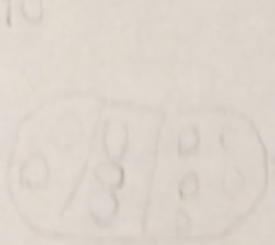

= 10

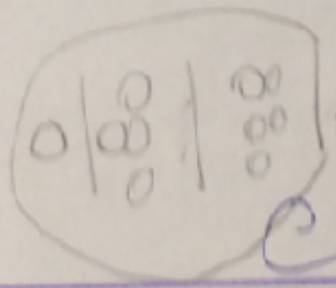

= 10 C

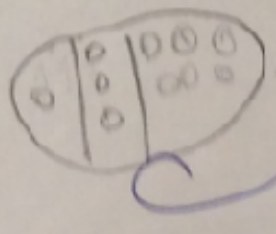

= 10 C

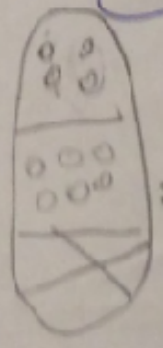

= 10 C

Reprodução da ficha do livro: El mundo del número E.G.B.1 - Oehl Palzkill - Marsinyach Daherases.

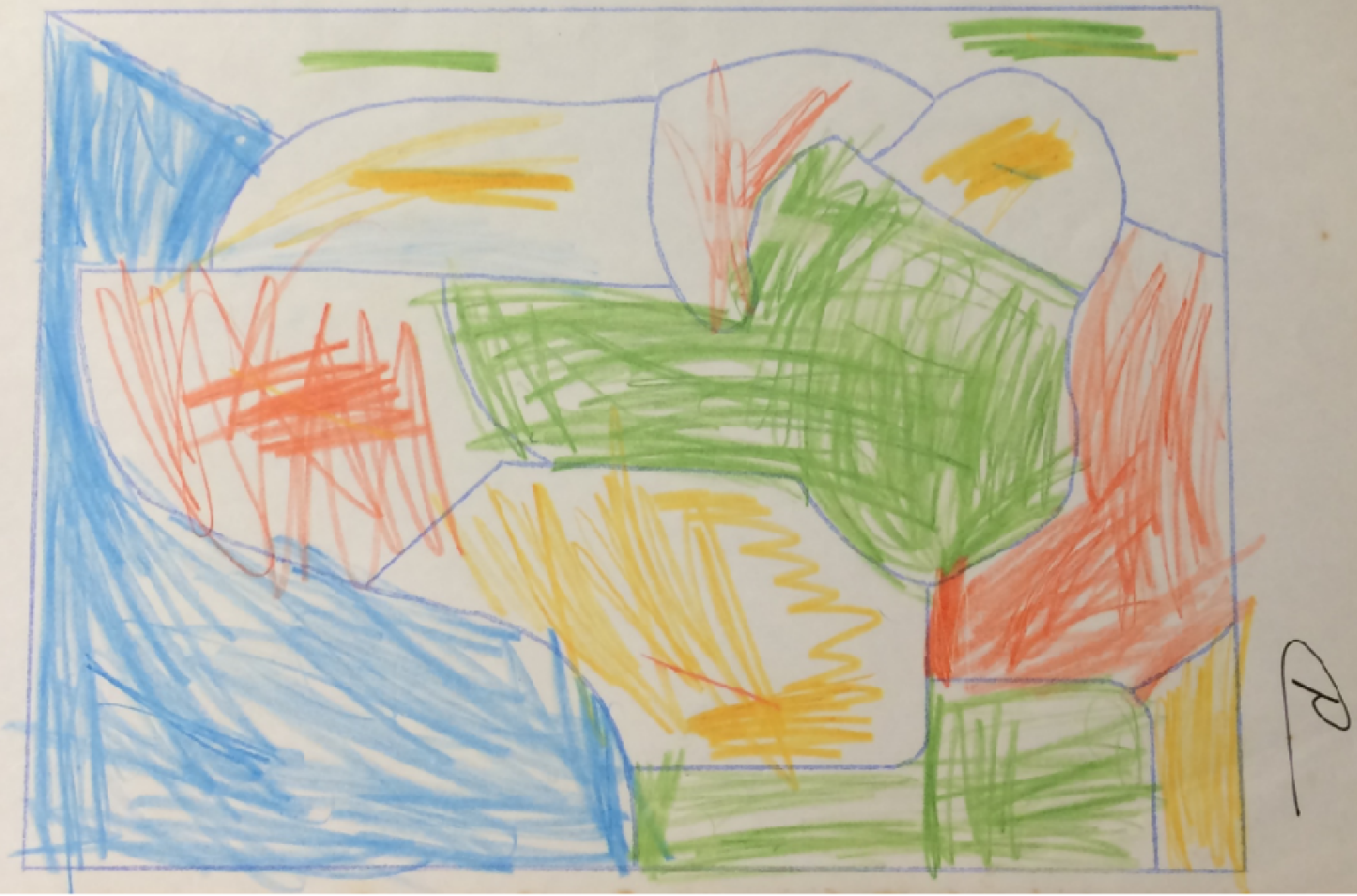

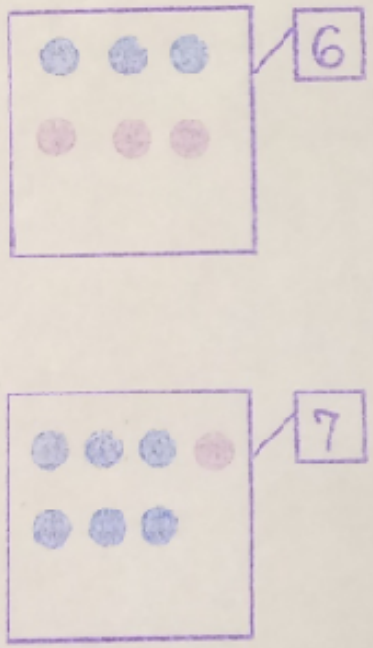

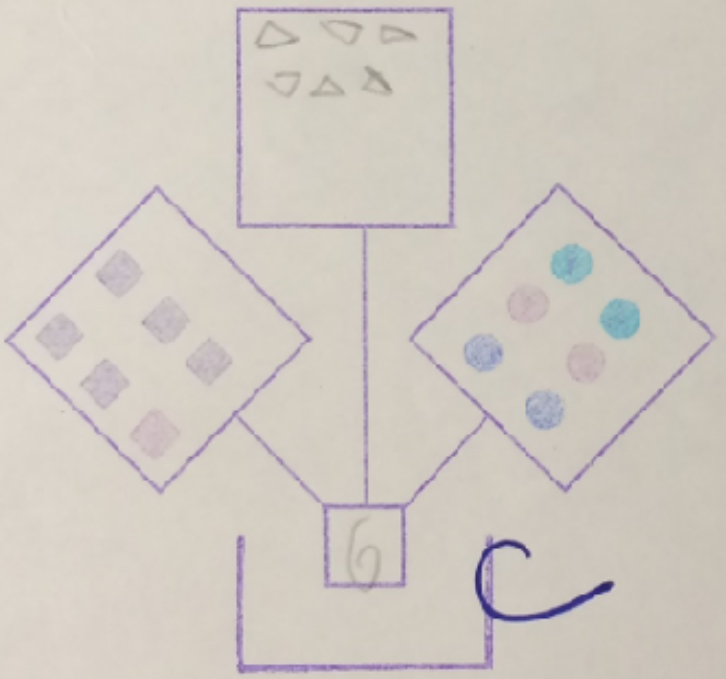

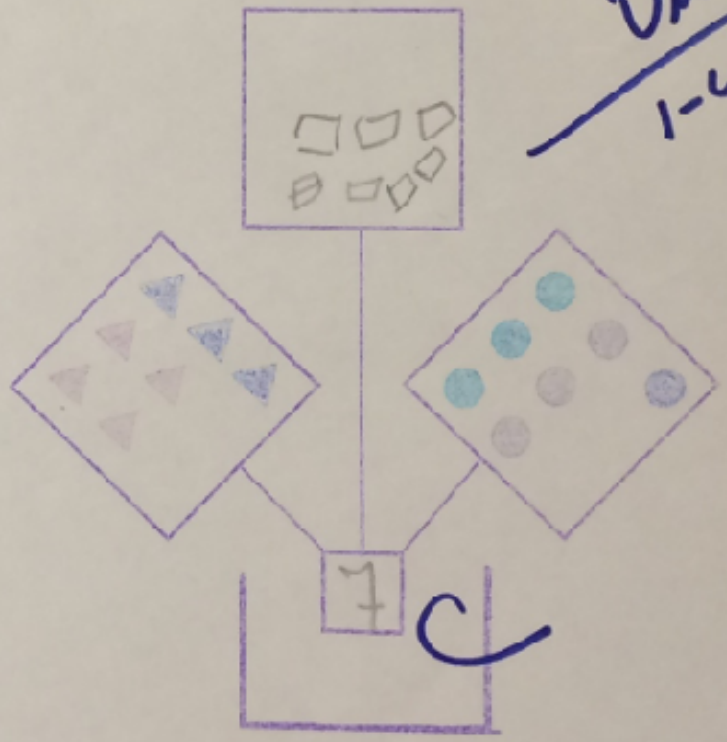

Com quatro cores pinte as regiões.(Usar as fichas coloridas e só depois pintar).

Duas regiões vizinhas não poden ter a mesma cor.

Visto
1-4-80

ESCOLA VERA CRUZ
1ª SÉRIE - 1980
MATEMÁTICA

☐ diferença
☐ semelhança

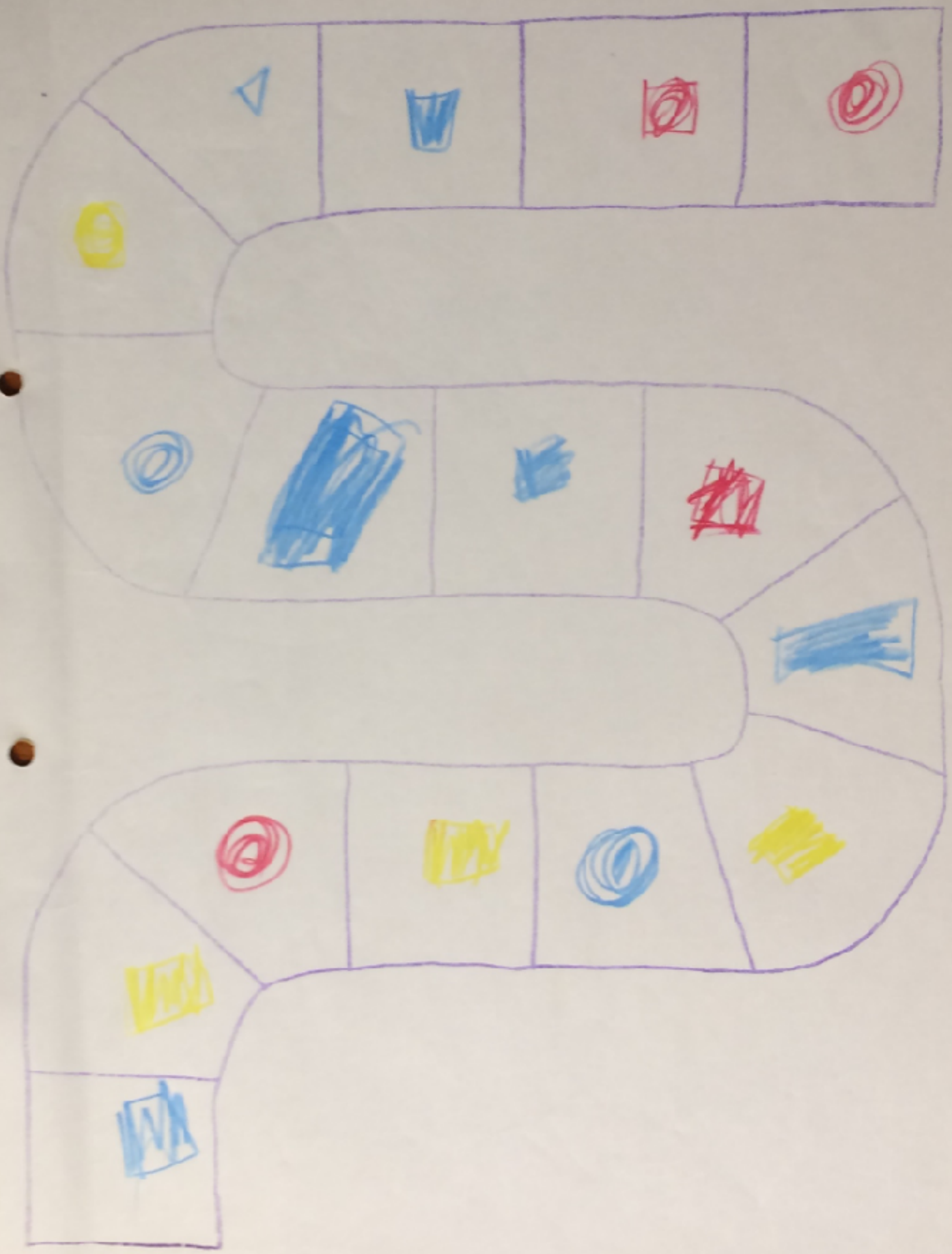

ESCOLA VERA CRUZ

NÍVEL I - 1980

1ª SÉRIE

Vilo
26-3-80

MATEMÁTICA - A.D.

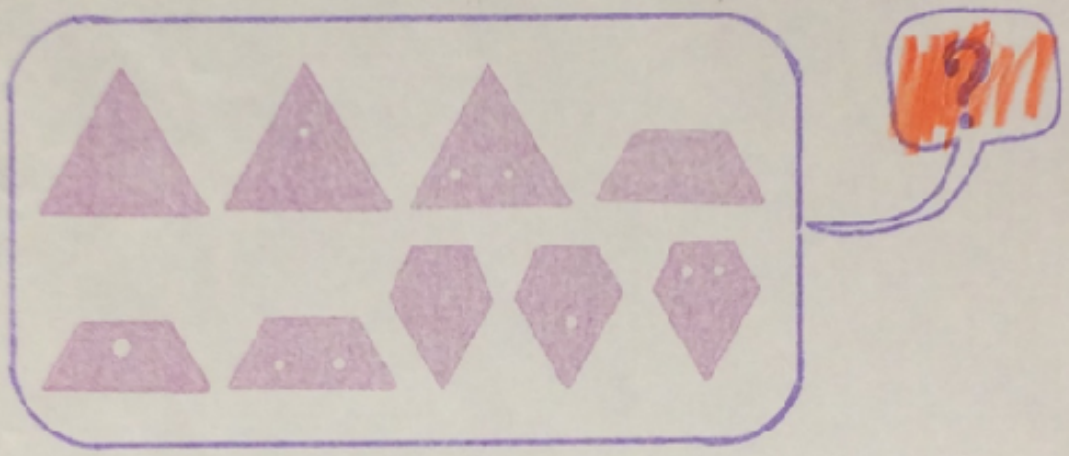

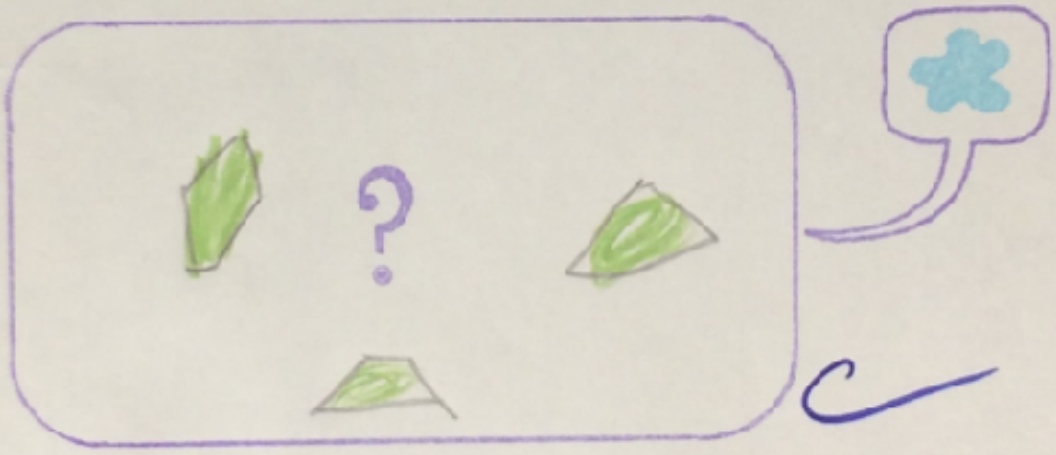

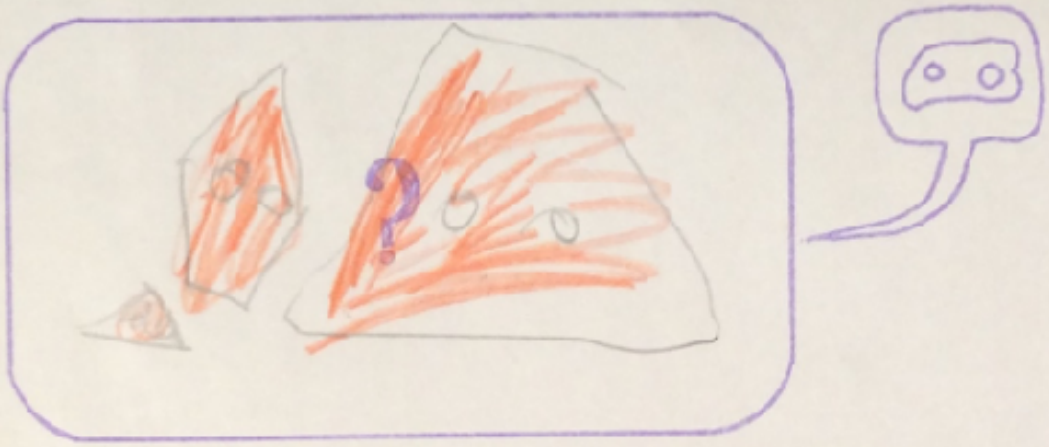

ESCOLA VERA CRUZ

NÍVEL I

1ª SÉRIE

NOME: _____ DATA: _____

MATEMÁTICA

FICHA N 2 2 (A.D.)

Tenho 9 bolas para distribuir entre 3 caixas. Como posso fazê-lo.

			2 + 6 + 1	9
			3 + 4 + 2	9 c
			3 + 3 + 3	9 c
			4 + 2 + 3	9 c
			3 + 4 + 2	9 c
			2 + 2 + 5	9 c
			2 + 4 + 3	9 c
			2 + 3 + 4	9 c
			3 + 2 + 4	9 c

P
11-03-80

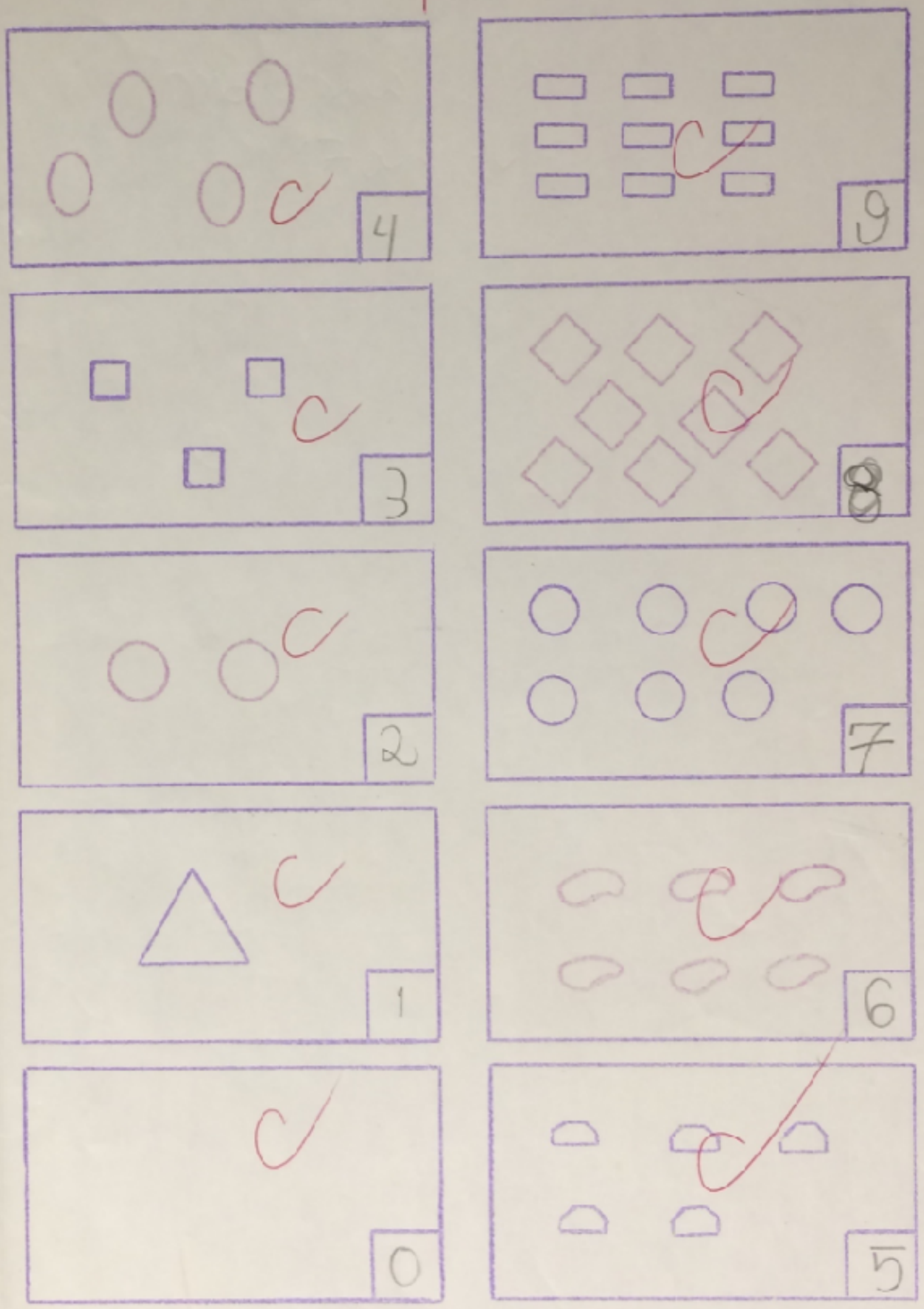

ESCOLA VERA CRUZ

NOME: MARCUS DATA: 12/3/80

MATEMÁTICA - J.III

Visto
12-3-80

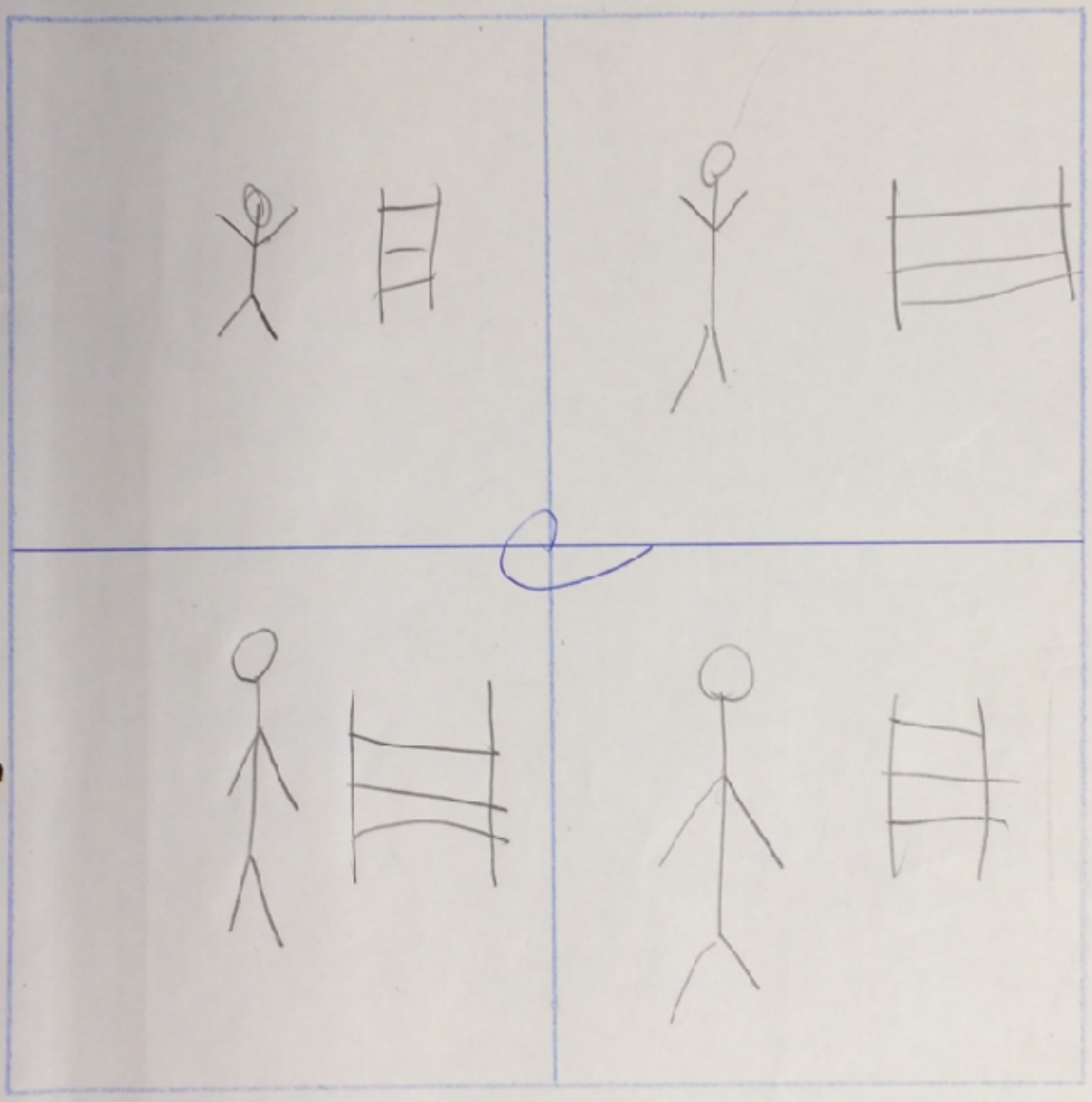

Arrume as peças do material nestas casas.

Registre com os códigos.

ESCOLA VERA CRUZ

NÍVEL I

1ª SÉRIE

NOME: _____ DATA: _____

26.3.80

FICHA N 2 1 (A.D.)

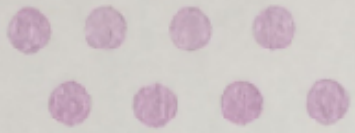

Tenho 8 bolas para distribuir em duas caixas. De quantas maneiras posso fazê-lo.

1		0		8
2		6	6	8
0		8		8
8		0		8
6		2	6	8
3		5		8
4		4		8

ESCOLA VERA CRUZ

NÍVEL I - 1980

1ª SÉRIE

MATEMÁTICA

N	1	0

Colocar o numeral correspondente:

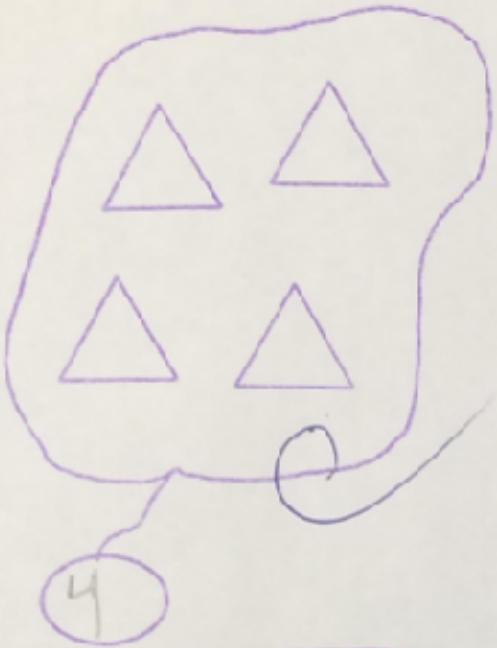

4

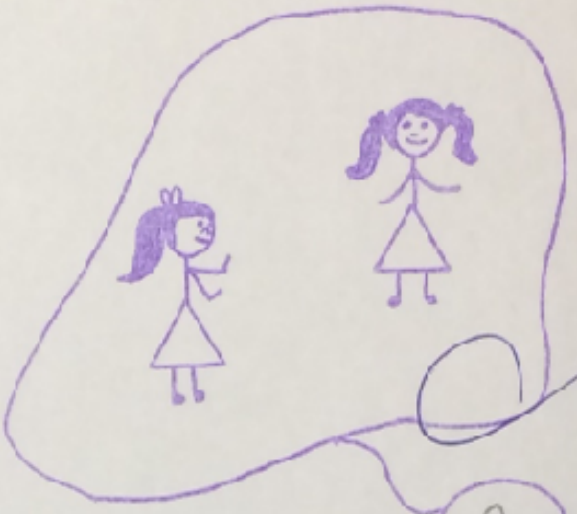

2

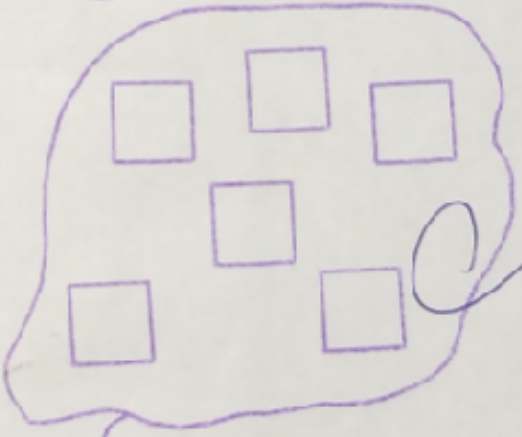

6

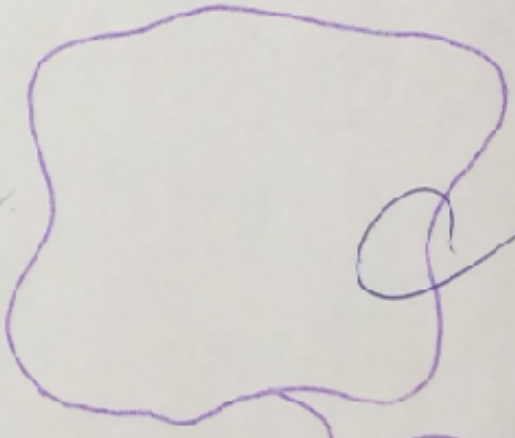

0

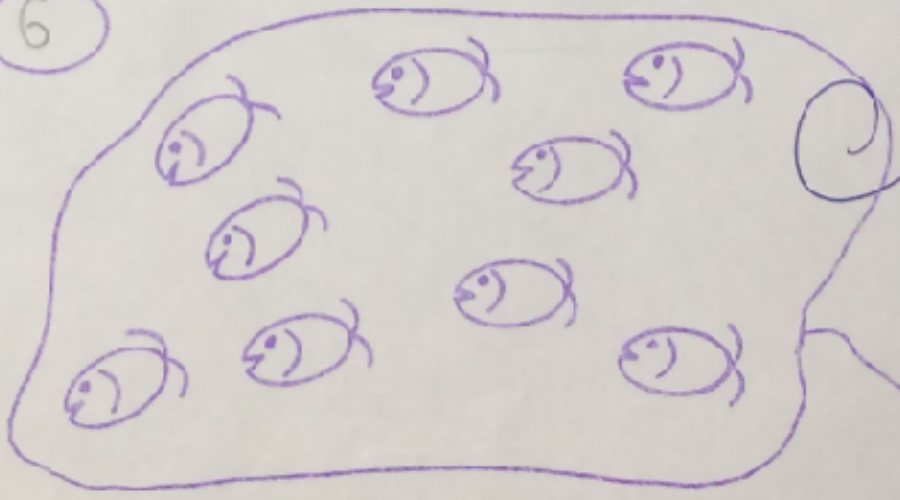

9

Kito.

ESCOLA VERA CRUZ

NÍVEL I - 1980

1ª SÉRIE

MATEMÁTICA

N	1	0

Colocar o numeral correspondente:

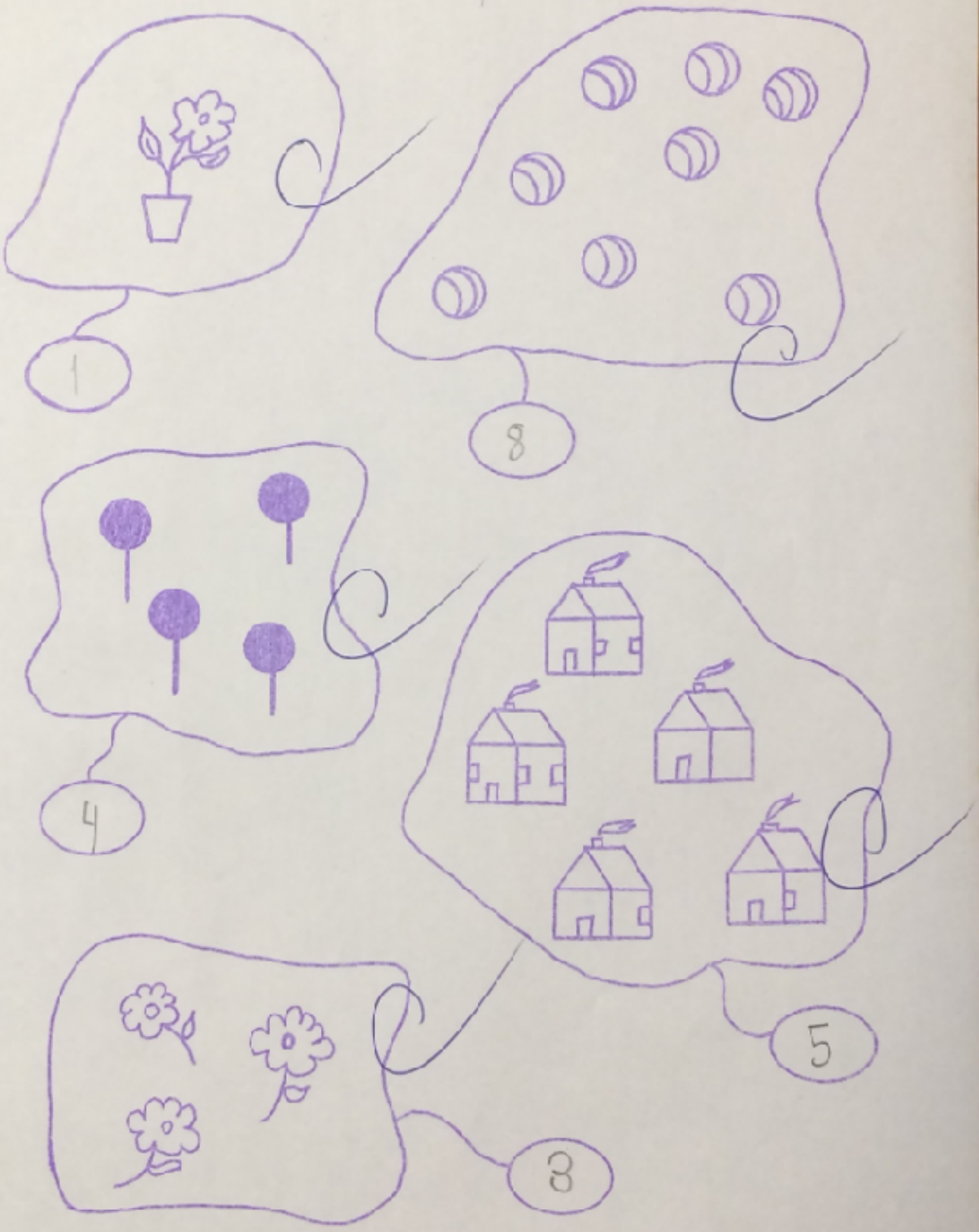

MARCOS 20-03-80

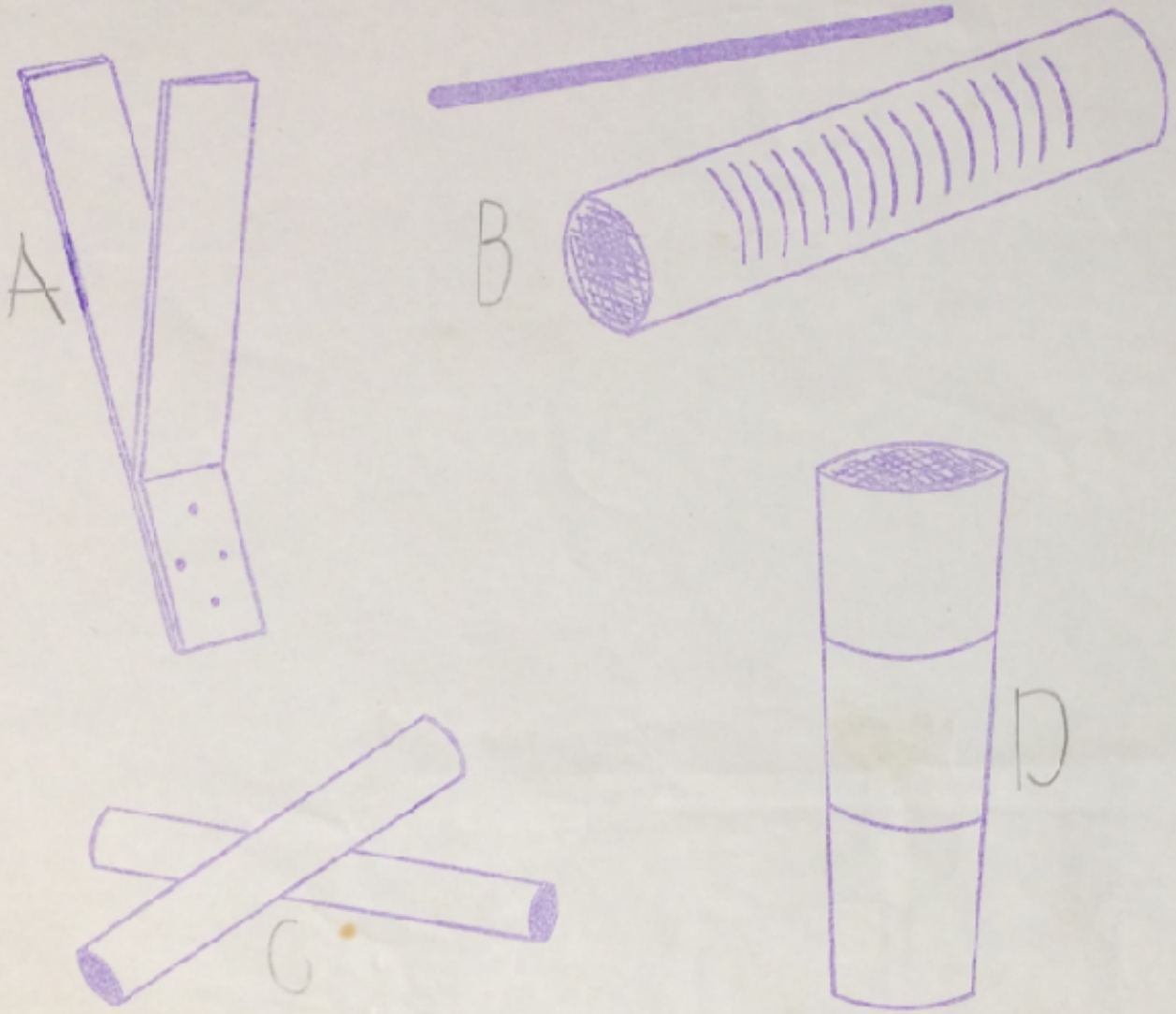

DITADO

1-	D	A			
2-	C	D	B		
3-	A	D	A	C	
4-	A	B	D	D	
5-	A B				
6-	C	D			
7-					
8-					
9-					

ESCOLA VERA CRUZ
1ª SÉRIE - 1980
MATEMÁTICA

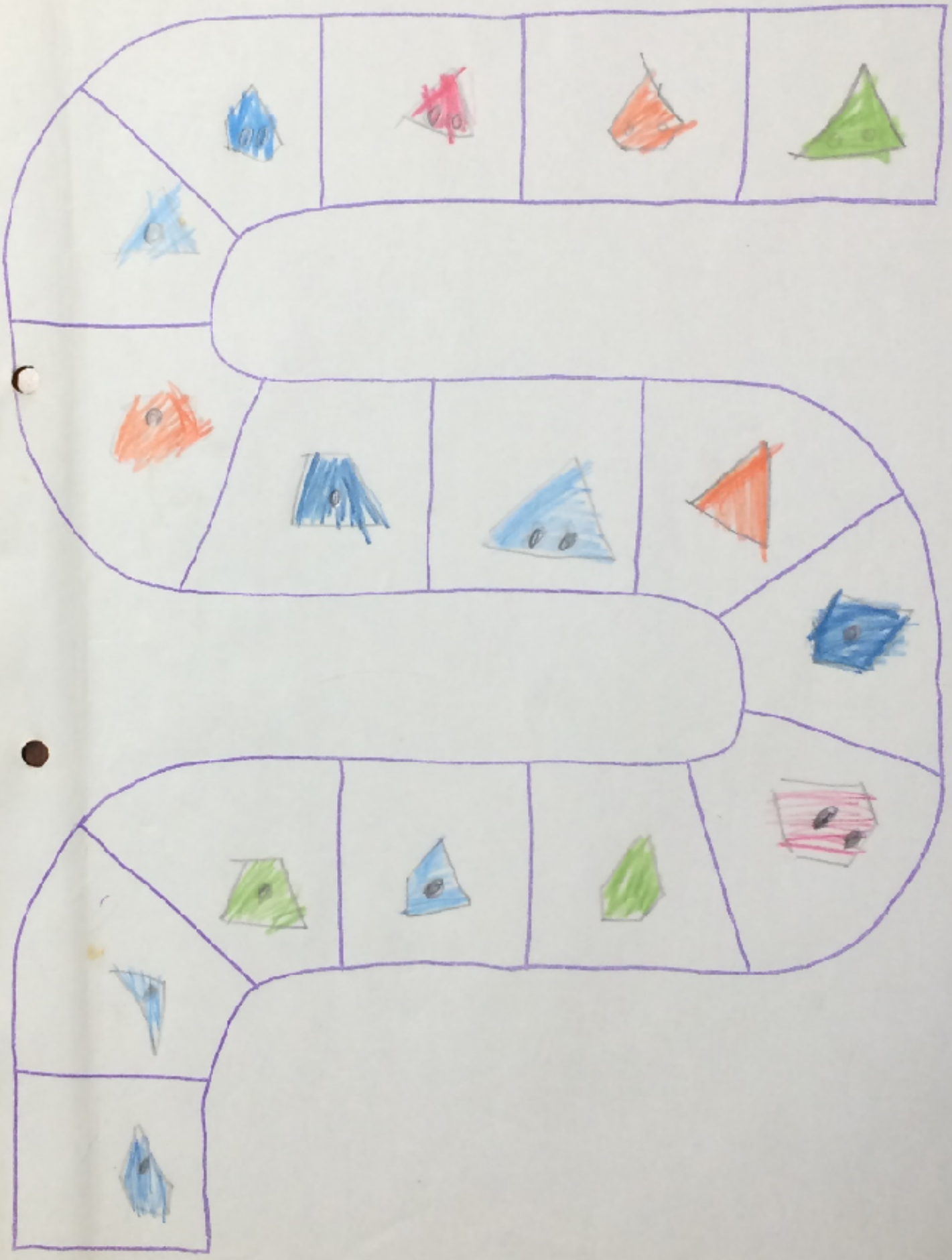

☒ diferença
☐ semelhança

N 1

8 8 8 8 8 8

8 8 8 8 8 8

8 8 8 8 8 8

8 8 8 8 8 8

8 8 8 8 8 8

9 9 9 9 9 9

9 9 9 9 9 9

9 9 9 9 9 9

9 9 9 9 9 9

9 9 9 9 9 9

N 1

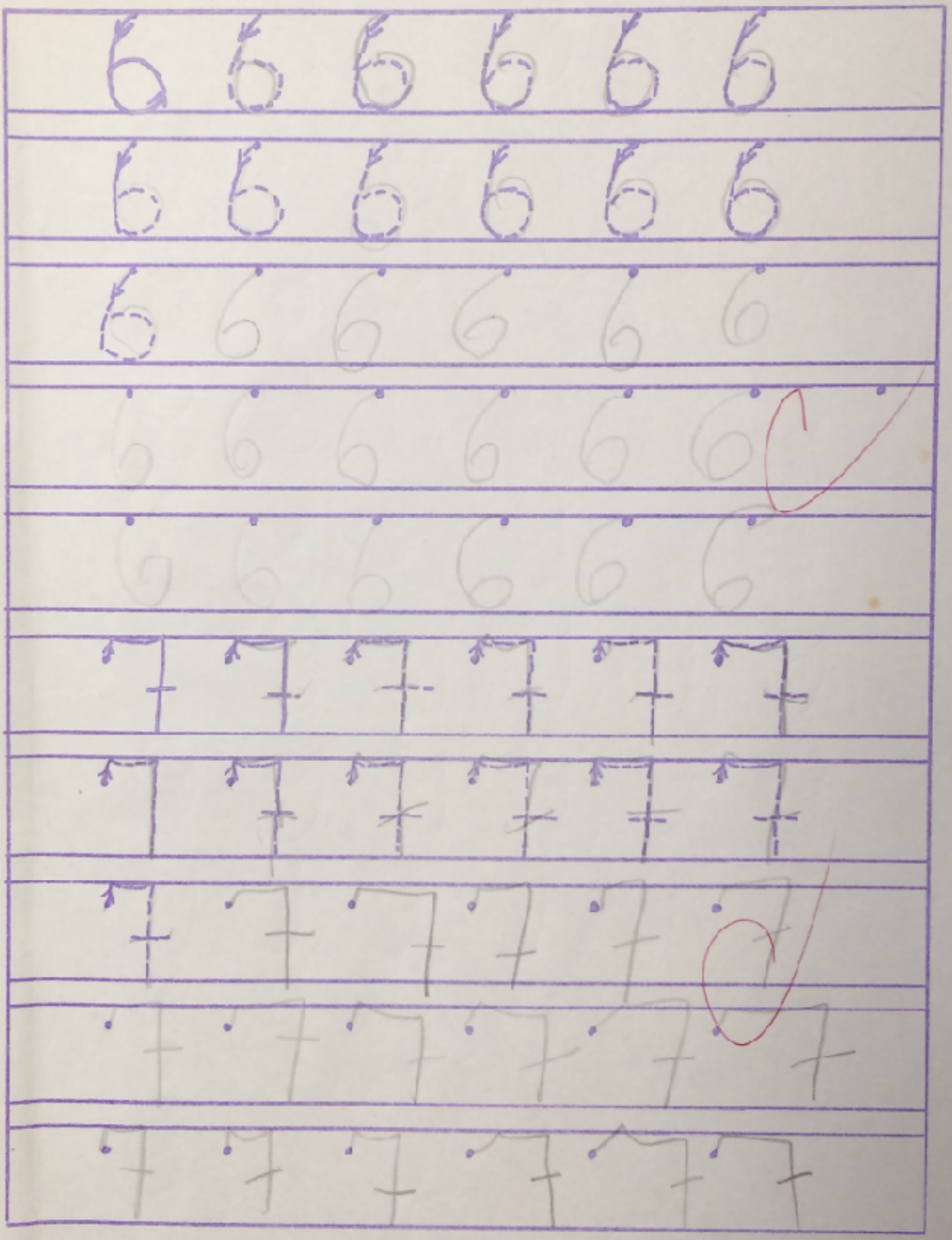

ESCOLA VILA CRUZ

NOME: _____ DATA: _____

MATEMÁTICA - J.III

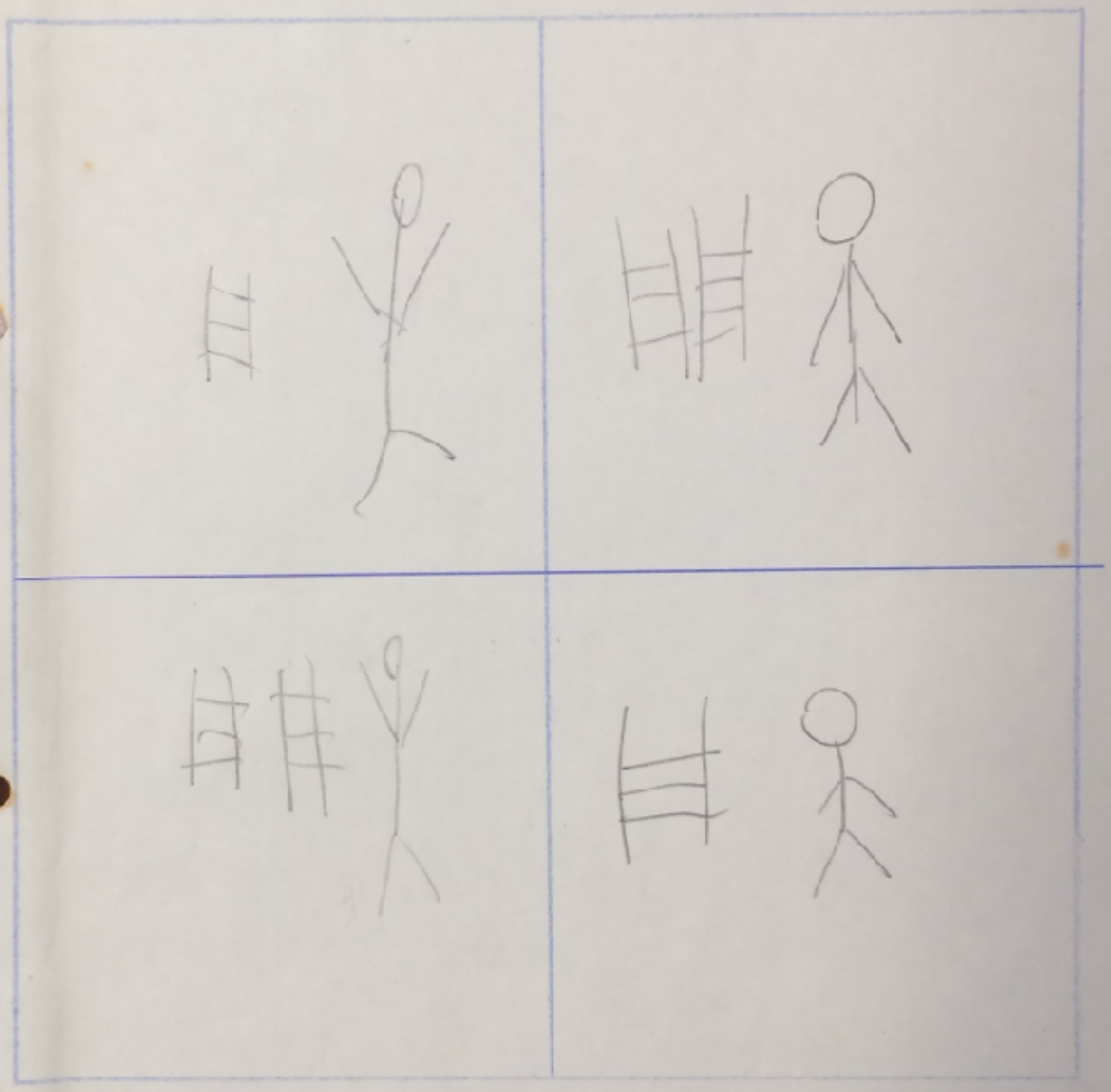

Arrume as peças do material nestas casas.

Registre com os códigos.

ESCOLA VERA CRUZ
NÍVEL I - 1980
MATEMÁTICA

7.3.80

LIÇÃO DE CASA

L.2

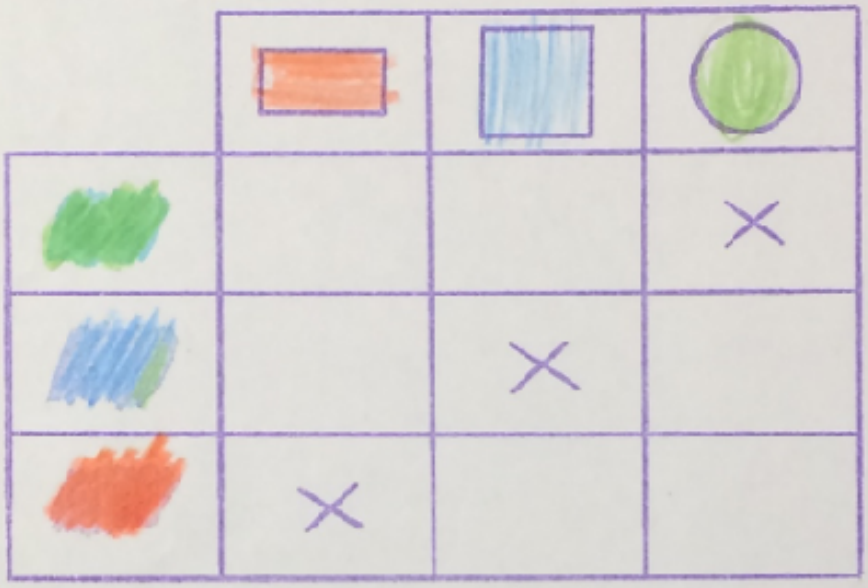

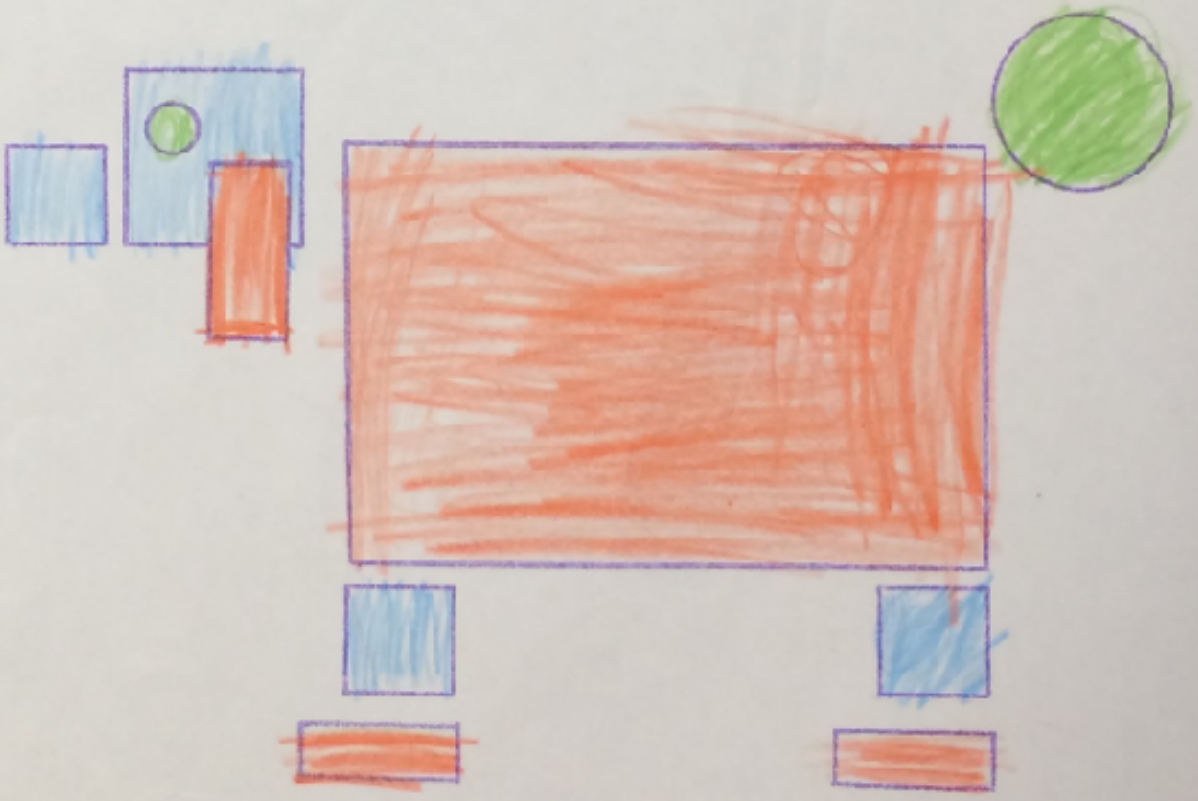

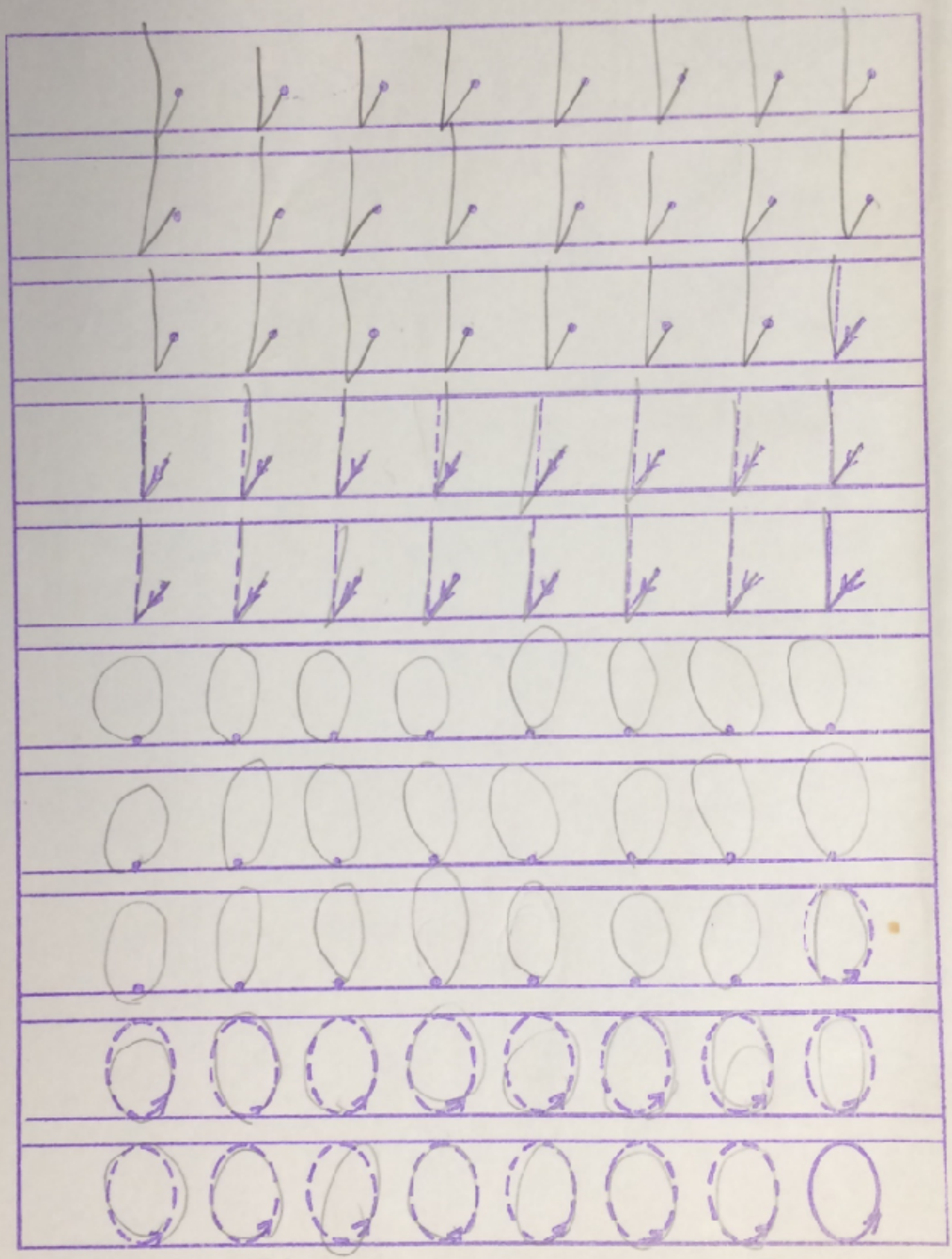

03-3-20

TN

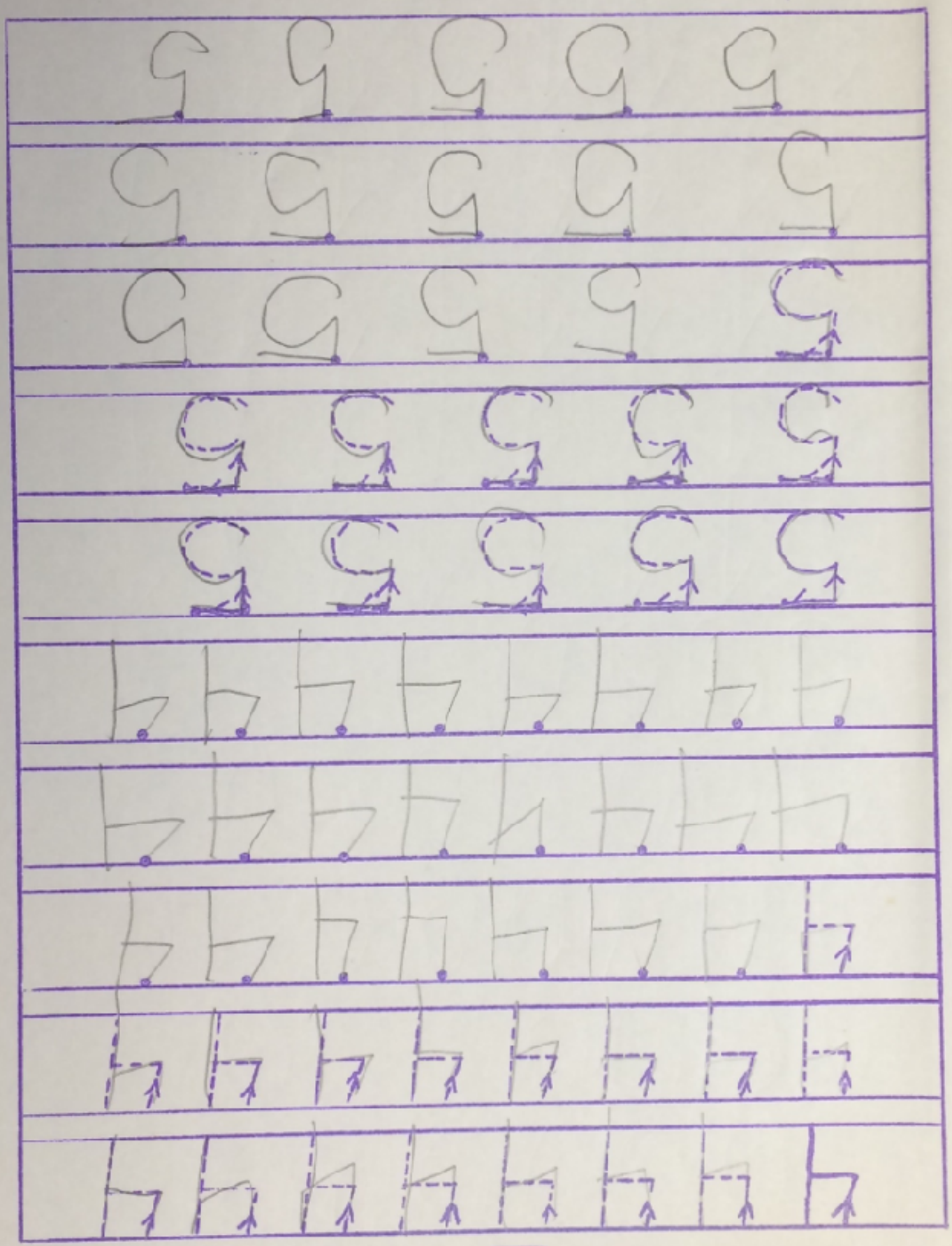

IN

Udo
7-3-80

N 1

Ende
7-3-80

2 2 2 2 2 2 2 2

2 2 2 2 2 2 2 2

2 2 2 2 2 2 2 2

2 2 2 2 2 2 2 2

2 2 2 2 2 2 2 2

3 3 3 3 3 3 3 3

3 3 3 3 3 3 3 3

3 3 3 3 3 3 3 3

3 3 3 3 3 3 3 3

3 3 3 3 3 3 3 3

P
28-2-80

ESCOLA VERA CRUZ

Nome: Murau Data: 28-2-80

Jardim II

MATEMÁTICA

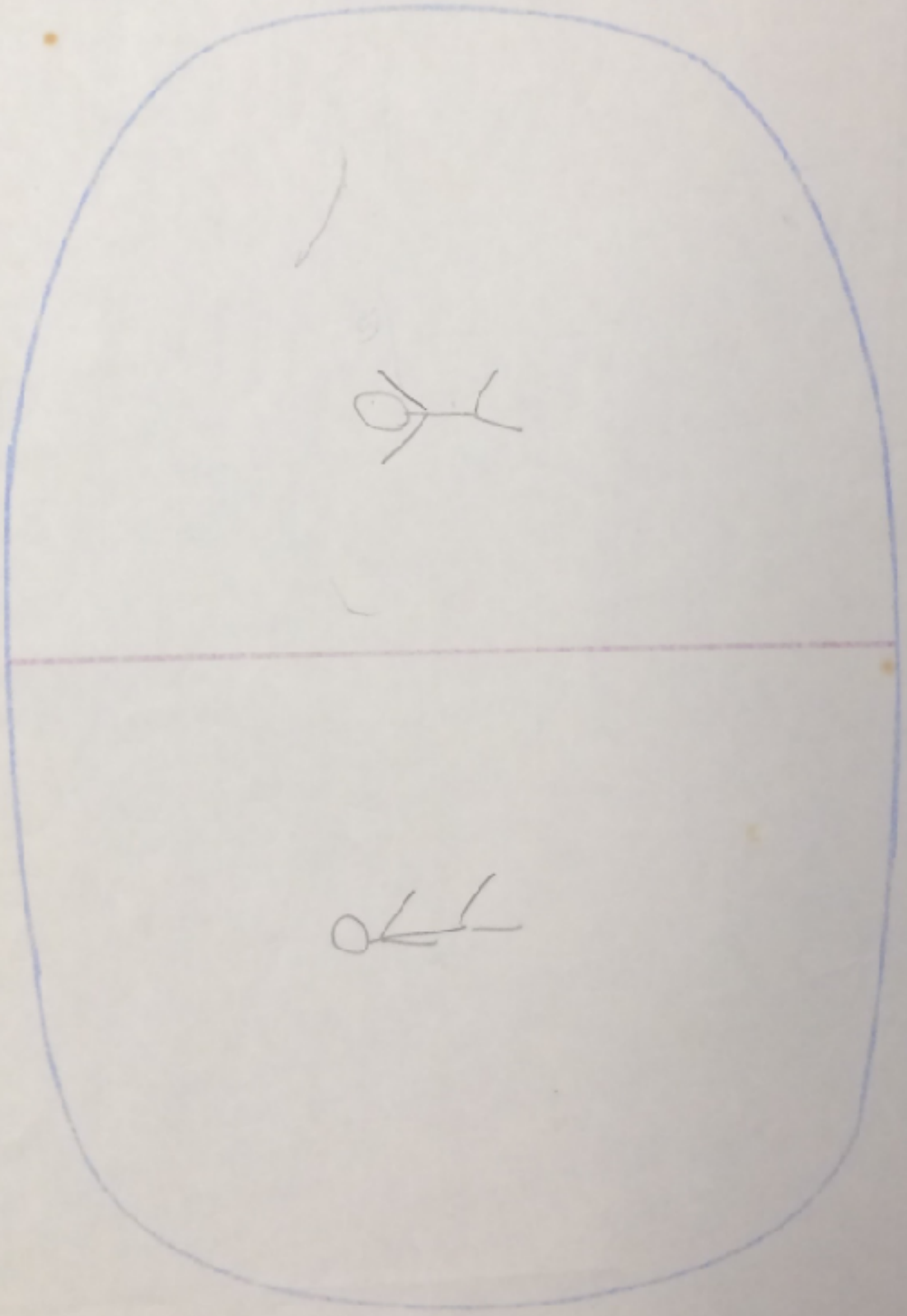

- Arrume as peças do material nestas casas com segredo. Registre com os códigos.