Alessandra
Bechara
Sanchez
2° ano

VERA CRUZ

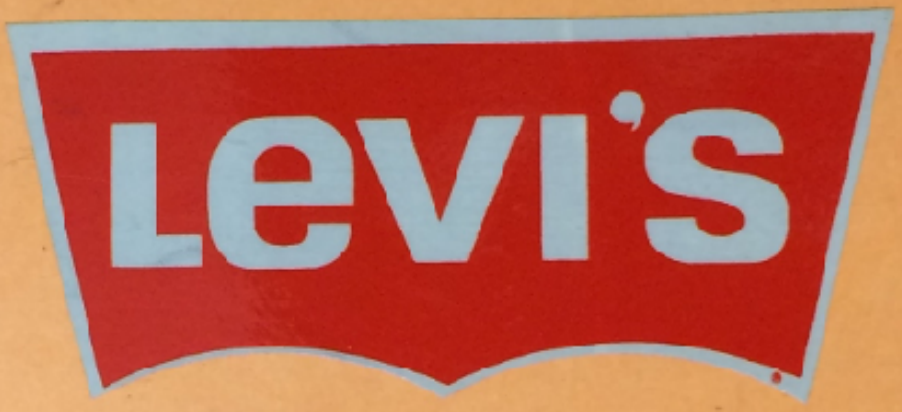

Outros conjuntos de fichas de matemática, que serão utilizados pela 2a. Série:

(*) OPERAÇÕES (1, 2, 3, 4 e 5)

LÓGICA

MULTIPLICAÇÃO 1

MULTIPLICAÇÃO 2

O conjunto com (*) está na pasta, os demais conjuntos serão entregues durante o ano, quando estiverem '' sendo desenvolvidas as unidades correspondentes.

VERA CRUZ

OPERAÇÕES

1

Nome: Alessandra . B . S.

2ª Série D tia Zezé

1977

Máquinas 1

1. Construa todos os conjuntos possíveis que tenham:

   - no máximo 2 patos
   - no máximo 2 cachorros

2.

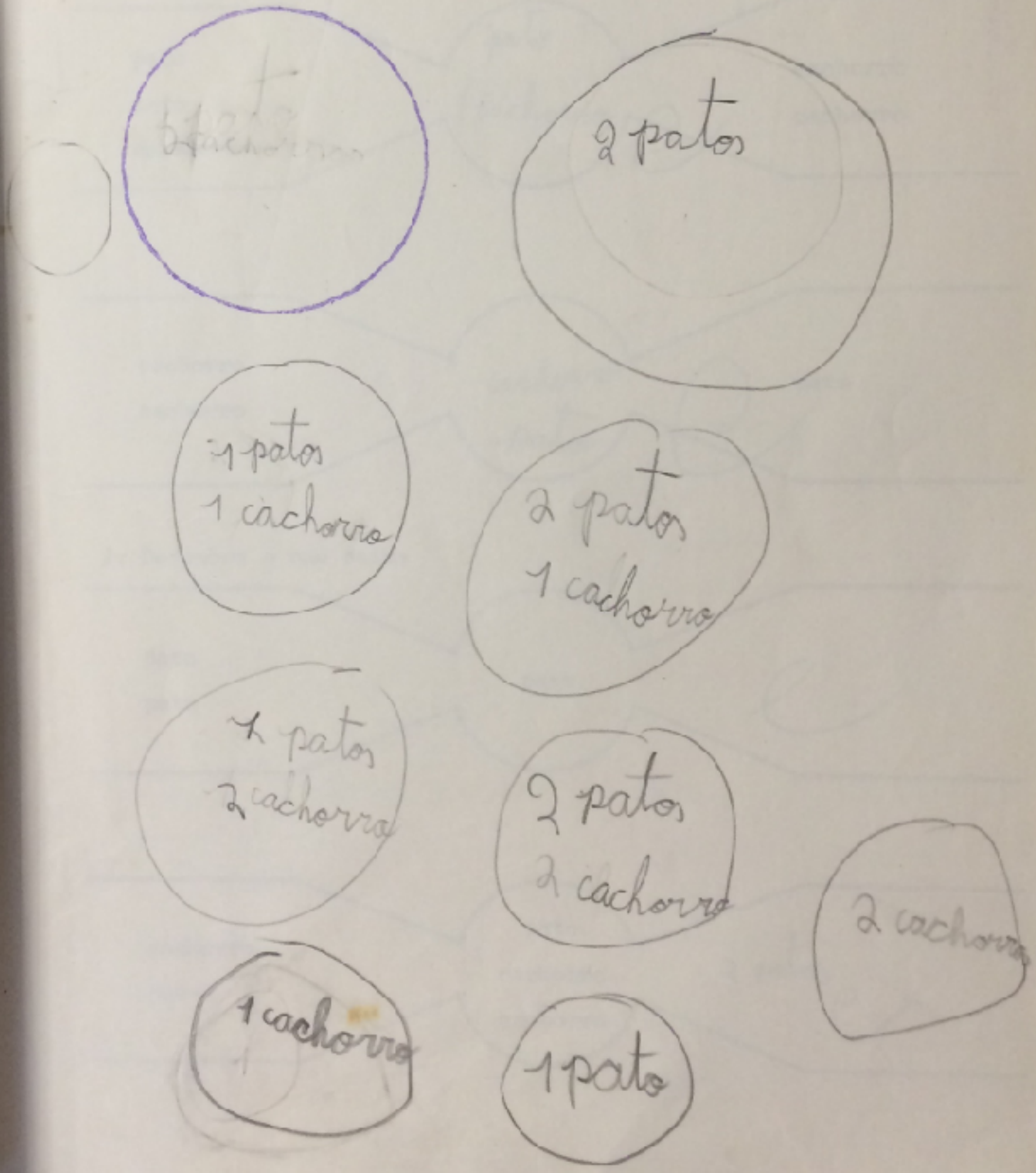

Desenhe ou Escreva cada conjunto, dentro de um círculo.

Máquinas 2

Os conjuntos da página anterior passaram pelas máquinas de Acrescente, que funcionam com estas regras:

3 iguais vão passear

1.

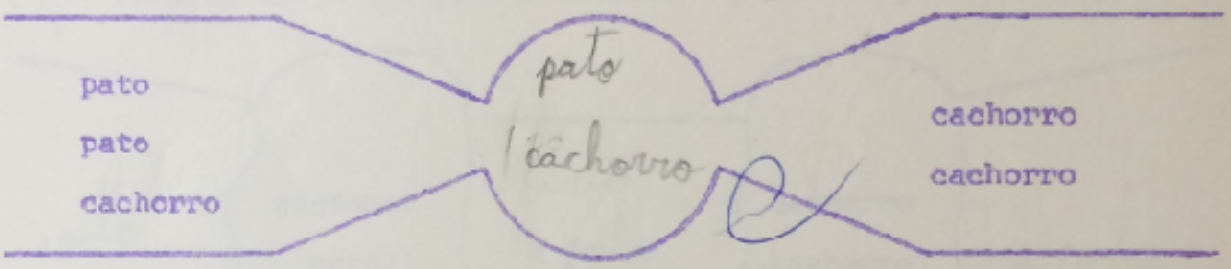

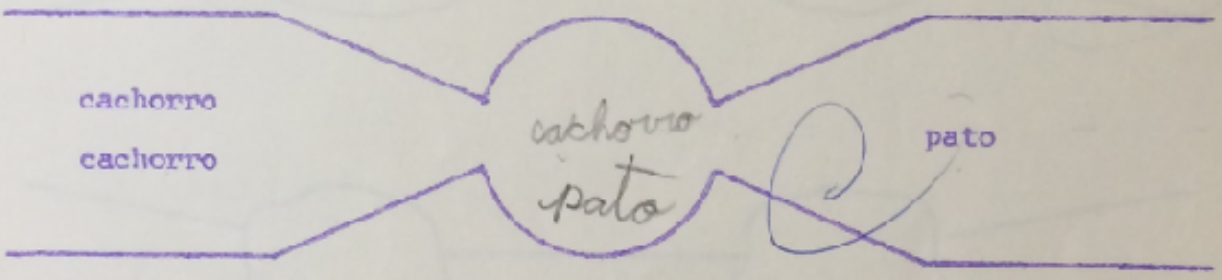

Descubra o que as máquinas acrescentam:

2.

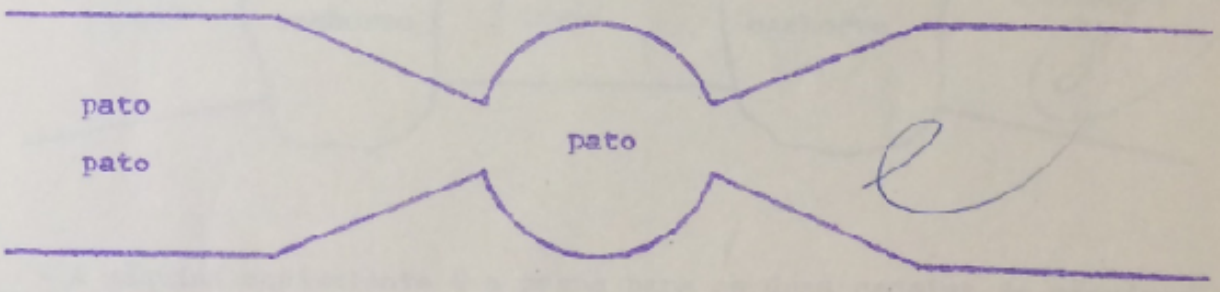

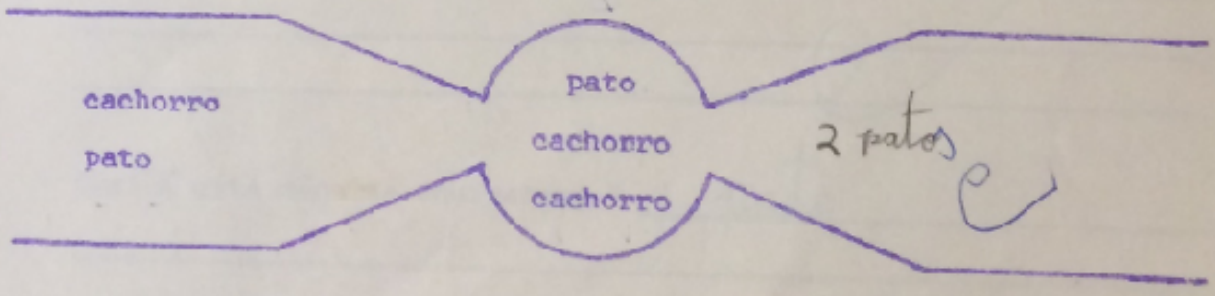

Descubra o que saiu:

Máquinas 3

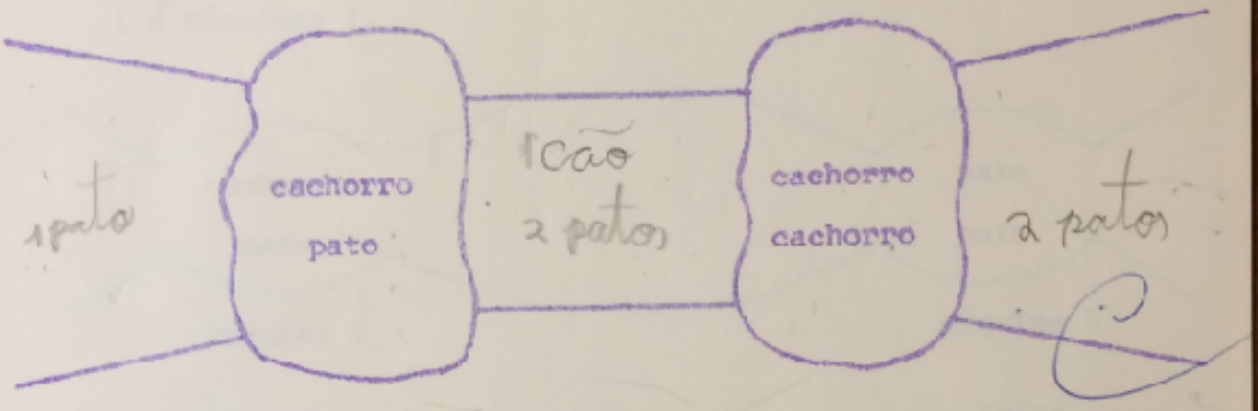

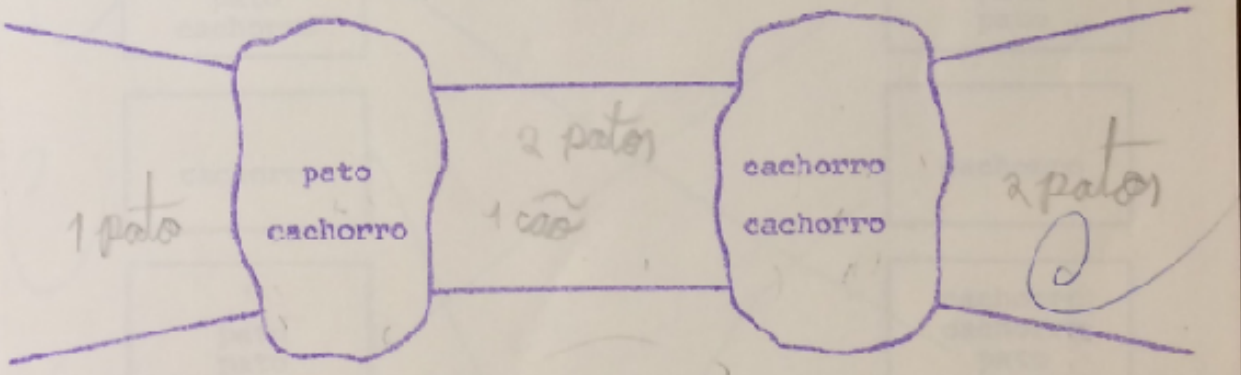

Agora, os conjuntos que você construiu na página 6, vão passar pelas máquinas de acrescente, que funcionam com esta regra:

3 iguais fogem

Escolha conjuntos para a entrada e passe-os pelas máquinas.

- A máquina equivalente é a mesma para as duas cadeias de máquinas acima? sim

- Qual é esta máquina equivalente? 1 pato

Máquinas II

Os conjuntos que você construiu na página 6, passaram pelas máquinas do acrescente que funcionam com a mesma regra:

3 iguais fogem

Ligue cada entrada com a sua saída passando pelas máquinas 1 e máquinas 2.

Máquina 1	Máquina 2
cachorro	pato
pato	pato

Entrada	Saída
pato pato cachorro	cachorro pato pato
cachorro	cachorro
pato pato	cachorro cachorro pato pato
pato	
cachorro cachorro	cachorro pato
	cachorro cachorro

Máquinas 5

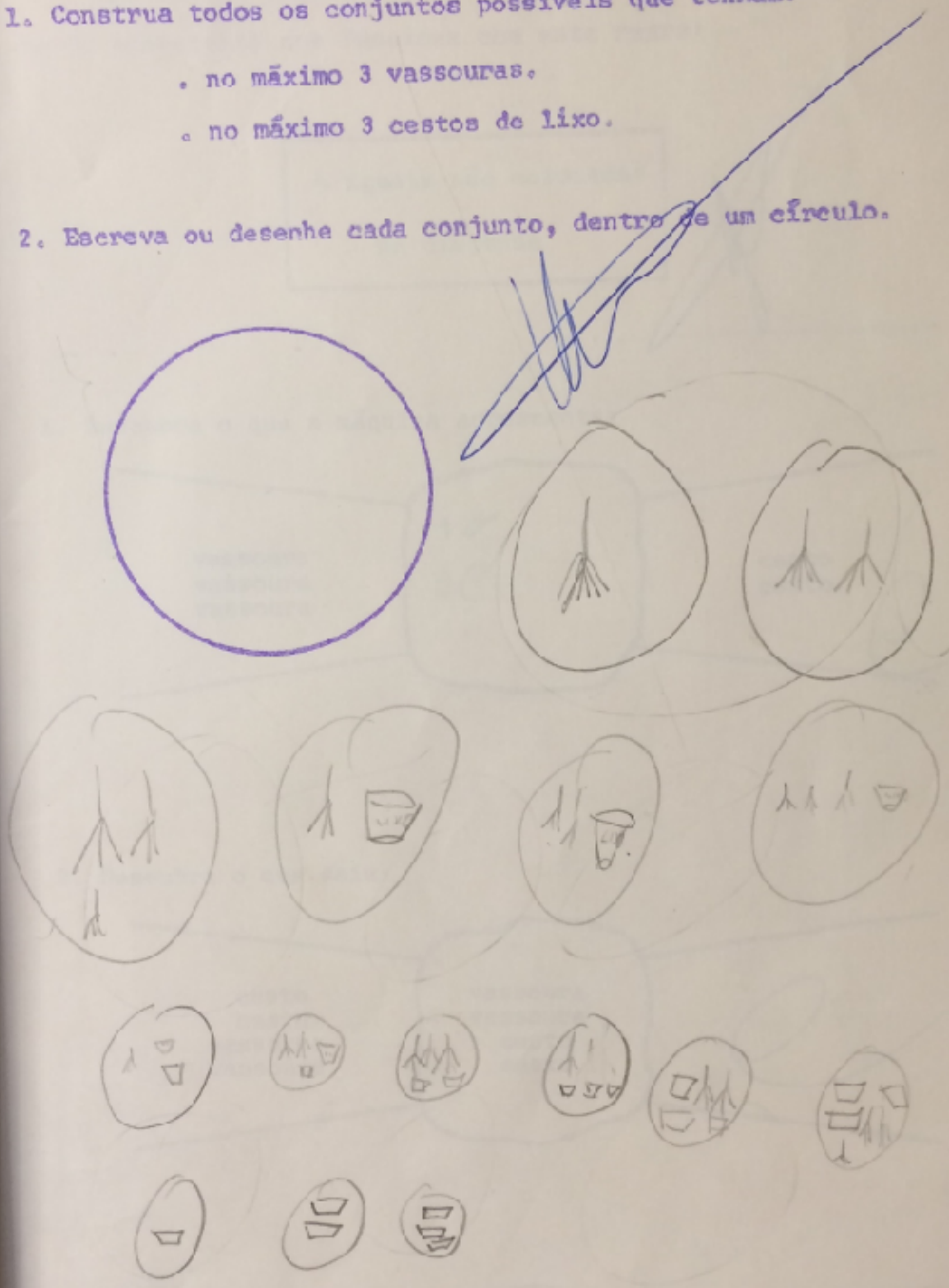

1. Construa todos os conjuntos possíveis que tenham:

   . no máximo 3 vassouras.

   . no máximo 3 cestos de lixo.

2. Escreva ou desenhe cada conjunto, dentro de um círculo.

Máquinas 6

Agora, os conjuntos que você desenhou, vão passar pela máquina do acrescenta que funciona com esta regra:

4 iguais são colocadas na dispensa

1. Descubra o que a máquina acrescenta:

vassoura
vassoura
vassoura

1 v
2 c

cesto
cesto

2. Descubra o que saiu:

cesto
cesto
vassoura
vassoura

vassoura
vassoura
cesto
cesto

vassoura
vassoura
cesto

vassoura
cesto

3 v
2 c

3. Descubra o que entrou:

2 v

vassoura
vassoura
vassoura
cesto

vassoura
cesto

3 C
1 v

cesto

vassoura

2. v
1. C

vassoura
cesto
cesto

vassoura
vassoura
vassoura
cesto
cesto
cesto

2 C
1 v

vassoura
vassoura
vassoura

cesto
cesto

Máquinas 7

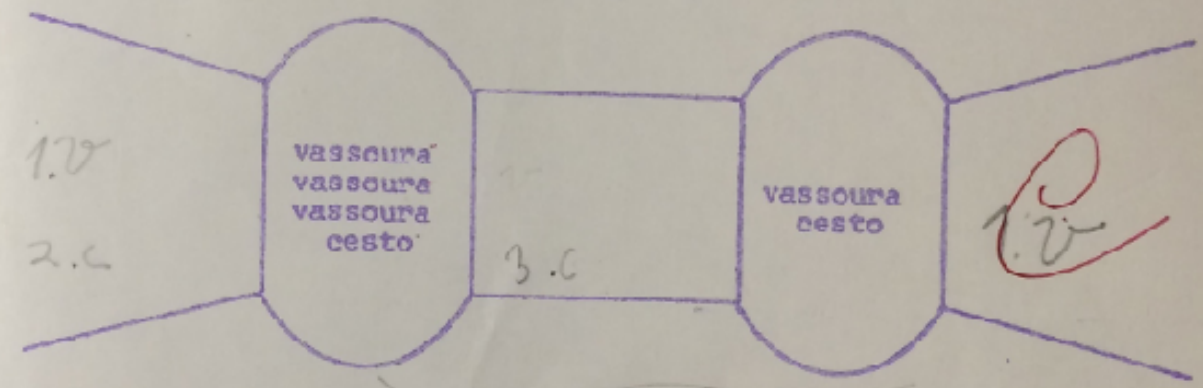

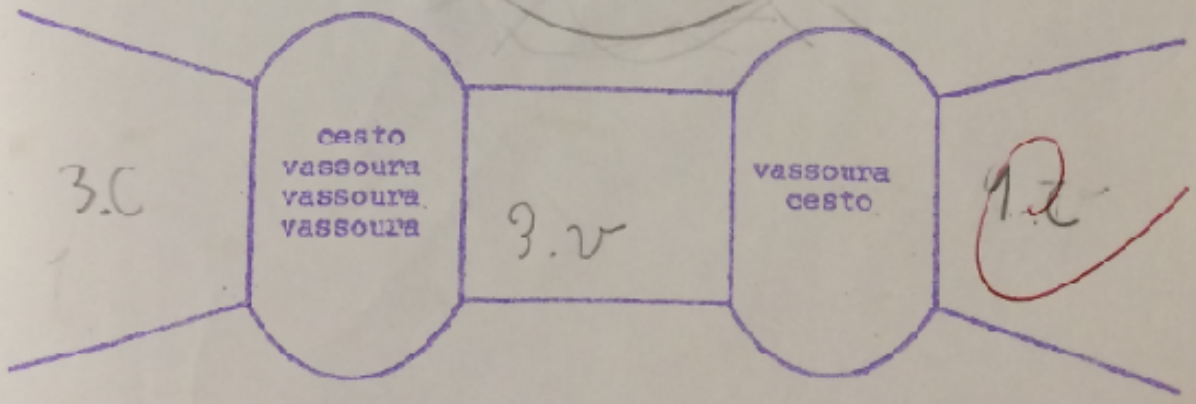

Os conjuntos da página 11, irão agora passar pelas máquinas de acrescente, que funciona com a mesma regra da página anterior:

4 iguais são colocadas na dispensa

Escolha conjuntos para a entrada e passe-os pelas máquinas.

- Qual a máquina equivalente de cada uma destas cadeias de máquinas? 2 certas x

VERA CRUZ

OPERAÇÕES

2

Nome: Alessandra B. S.

2a. Série D tia Zezé

1977

Máquinas 1

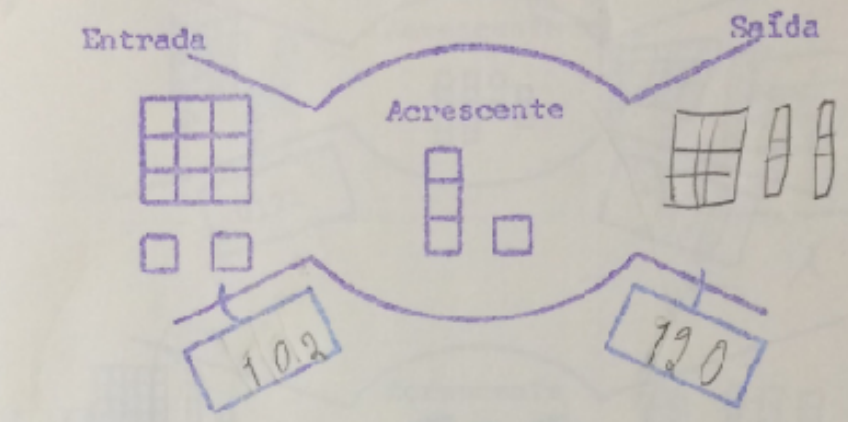

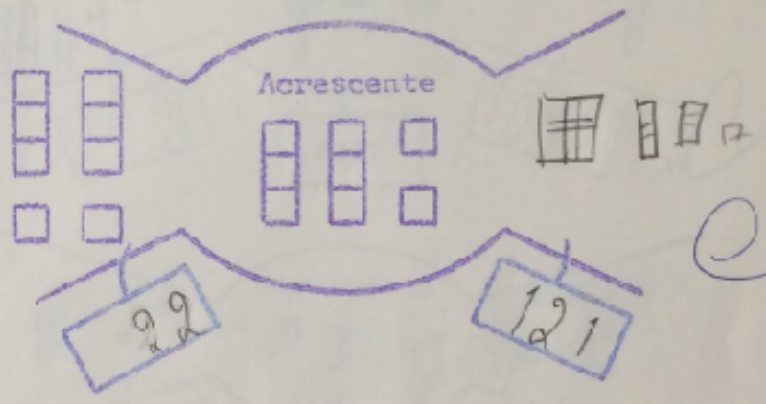

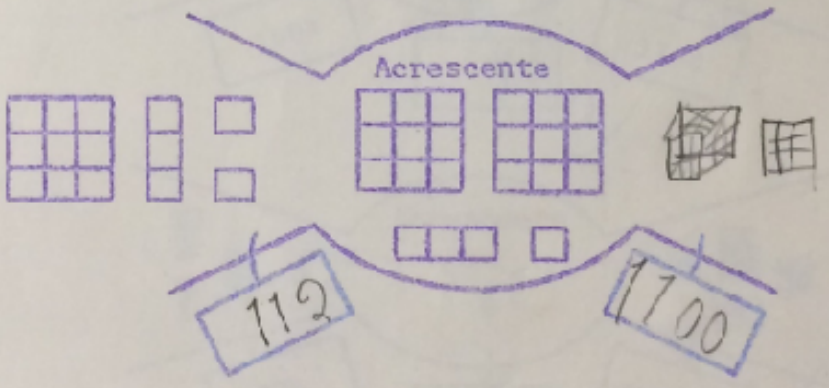

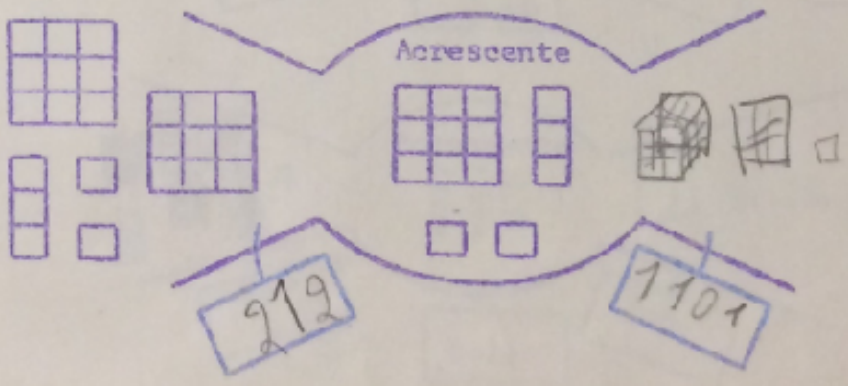

. Observe estas máquinas.

. Descubra as saídas.

. Coloque os códigos.

BASE - 3

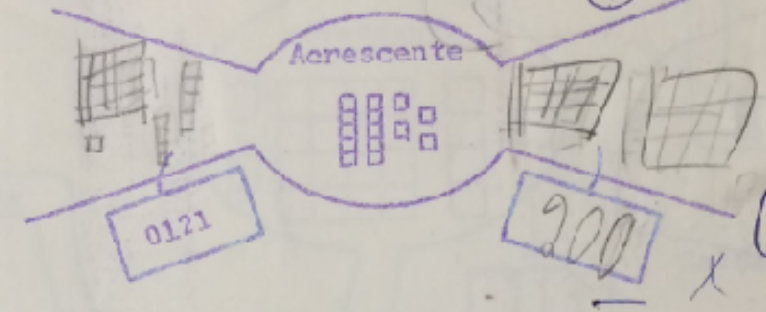

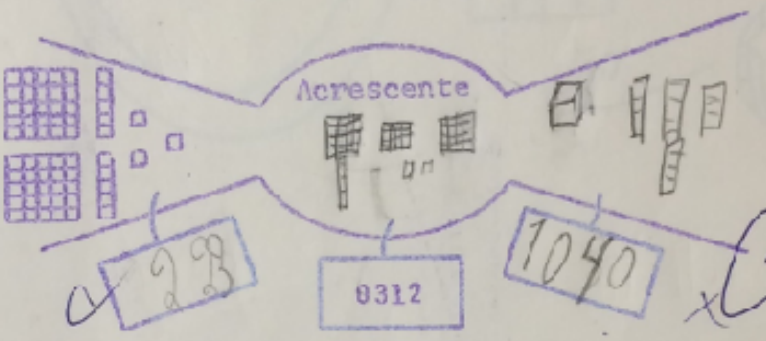

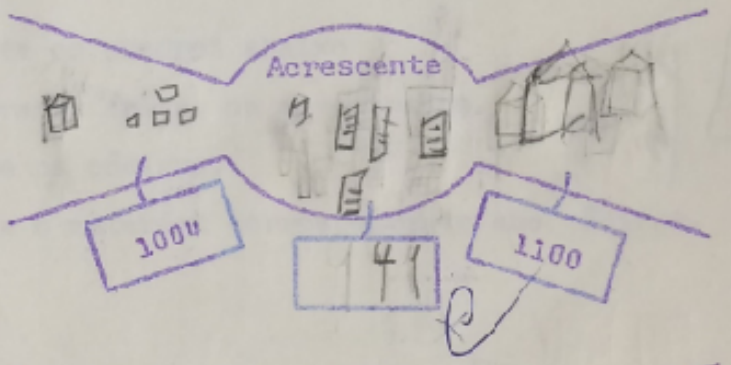

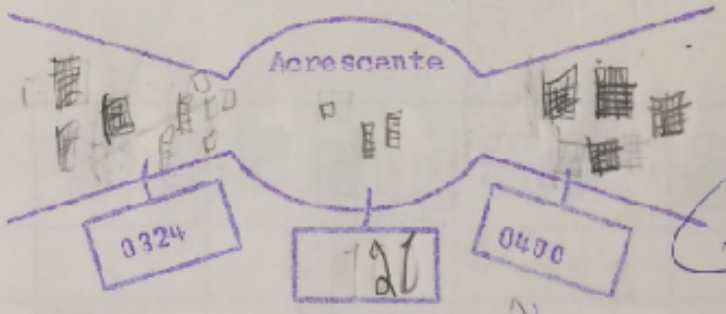

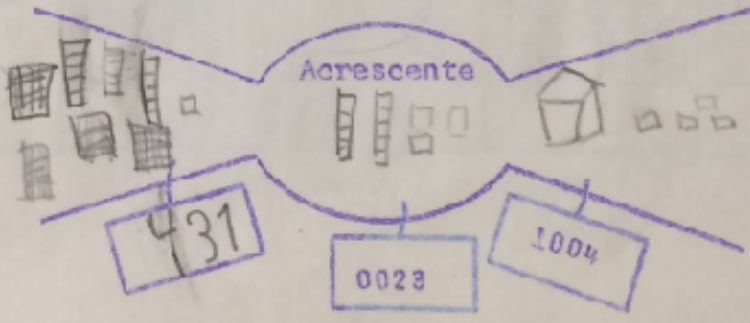

Máquinas 2

. Observe estas máquinas.

. Descubra as saídas.

. Coloque os códigos.

. Desenhe o material correspondente a cada código.

Entrada BASE - 5 Saída

Máquinas 4

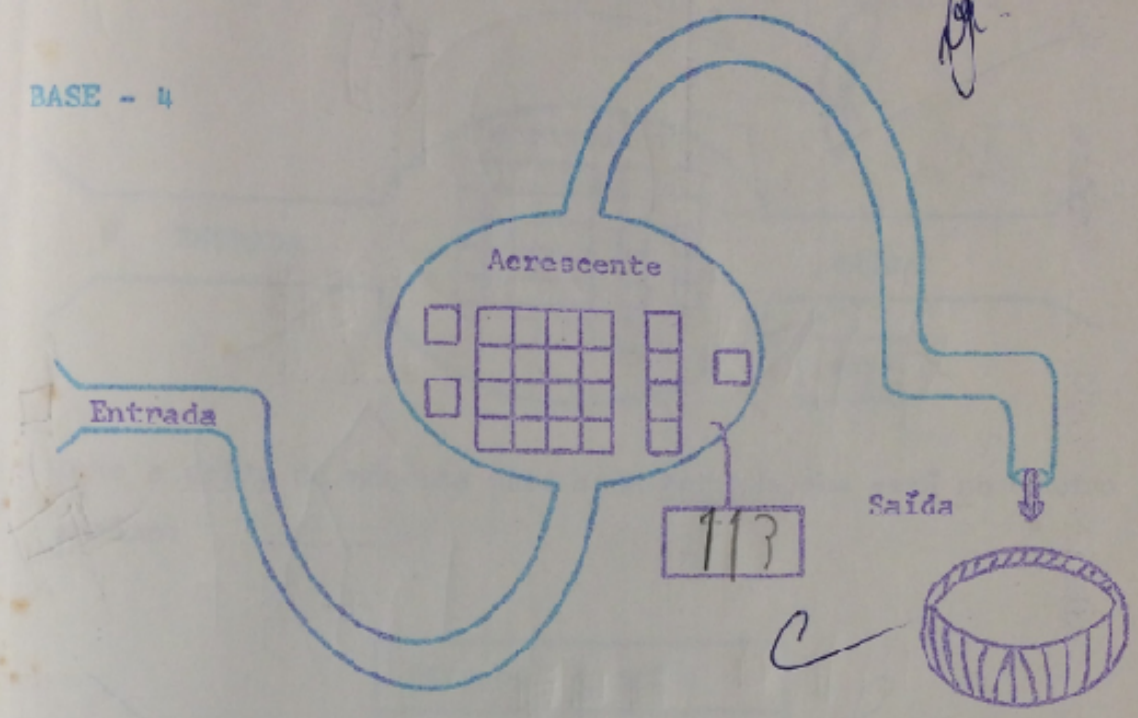

BASE - 4

. Complete os quadros abaixo

. Descubra as saídas ou as entradas.

. Coloque os códigos.

. Desenhe o material correspondente aos códigos.

				ENTRADA
13	22	0222	113	231 código
				SAÍDA
132	201	10001	232	1010 código

1.

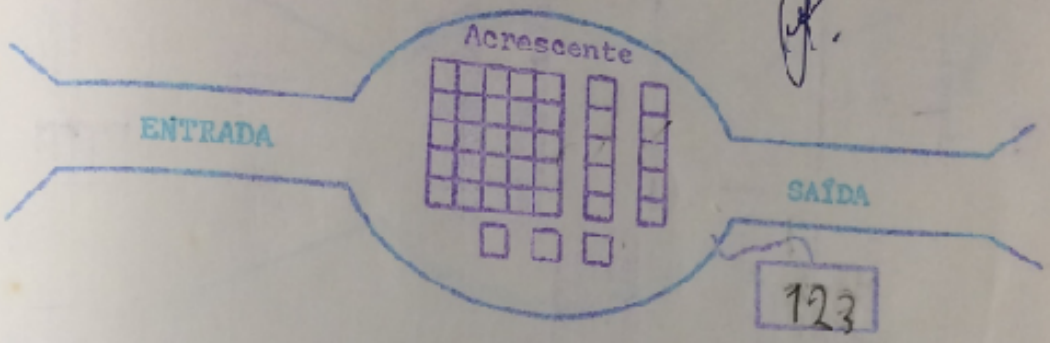

Observe esta máquina de Acrescente:

BASE - 5

- Ache a saída da máquina para cada entrada que está no quadro abaixo:

ENTRADA	SAÍDA
1042	1220
0034	212
1122	1300
0333	1011
0221	344

2.

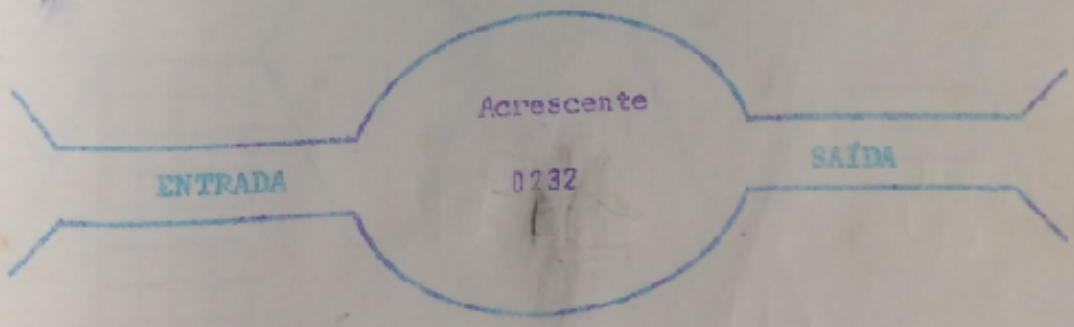

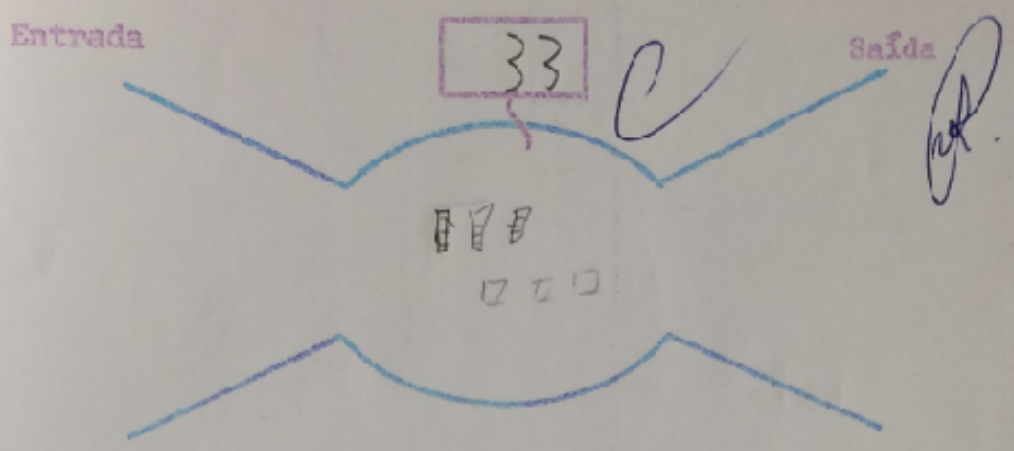

Agora, observe esta outra máquina:

- Ache as entradas desta máquina para cada saída:

ENTRADA					
SAÍDA	1040	2000	0401	0300	0323

BASE - 4

1.

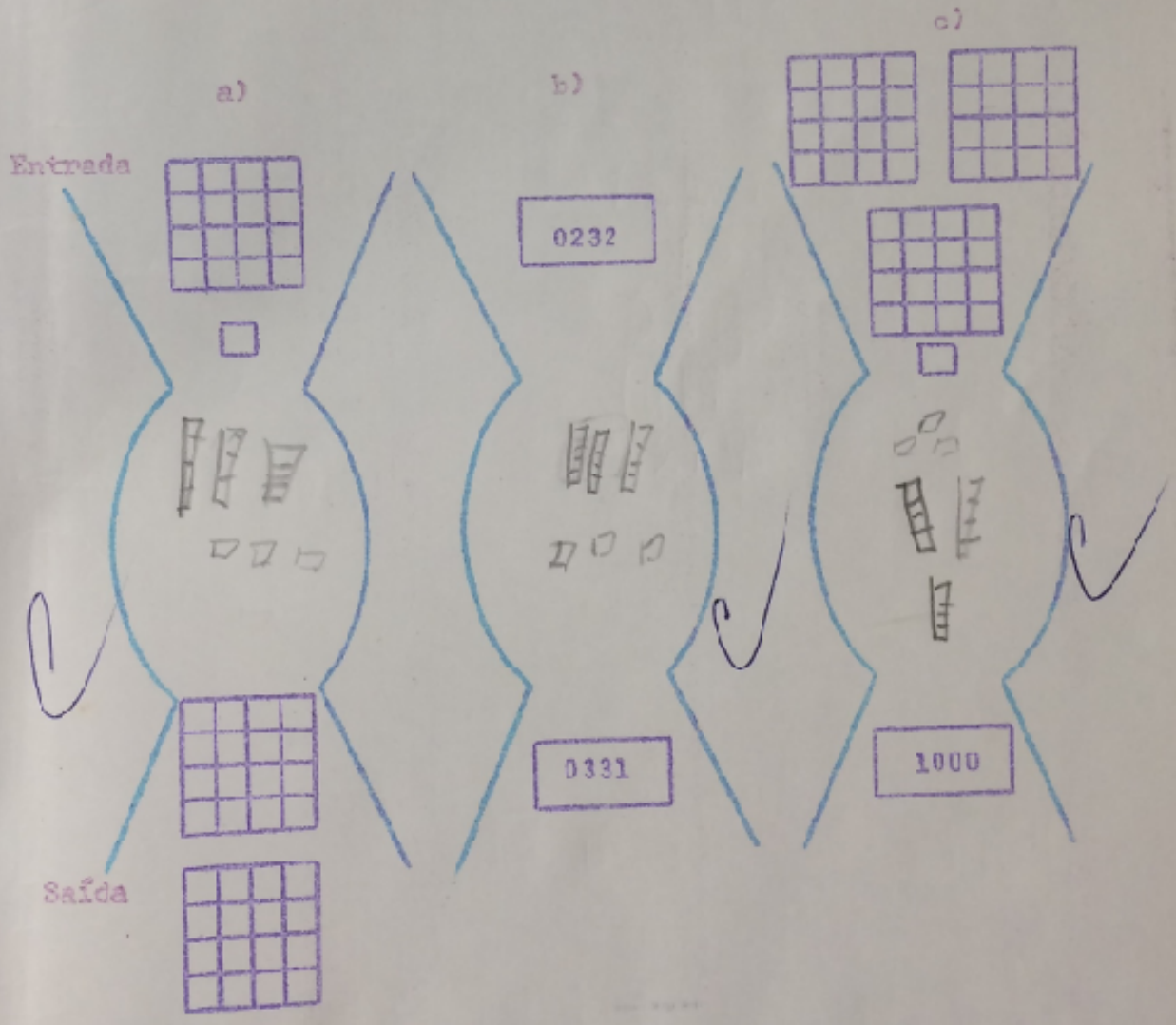

Esta máquina verde representa a lei das seguintes máquinas:

- Descubra a lei destas máquinas.
- Complete todas as máquinas.

VERA CRUZ

OPERAÇÕES

3

Nome: Alessandra Bechara Sanches

2a. série D tia Zezé

1977

Máquinas - 1

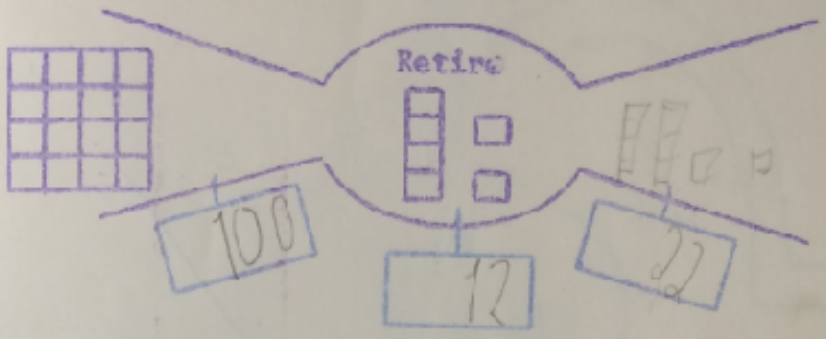

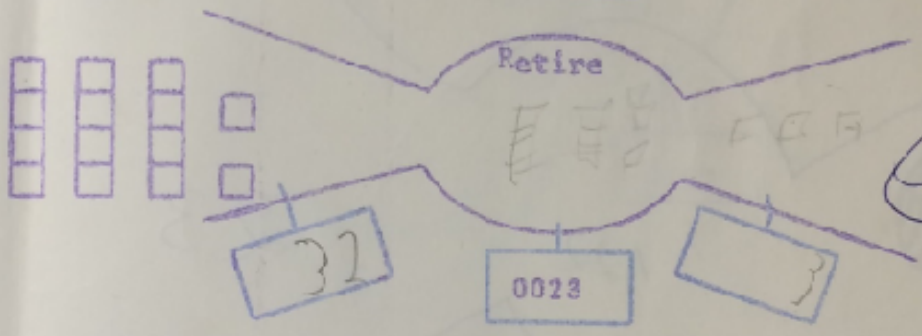

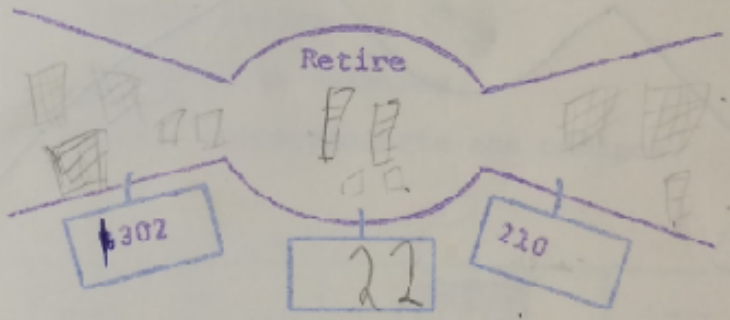

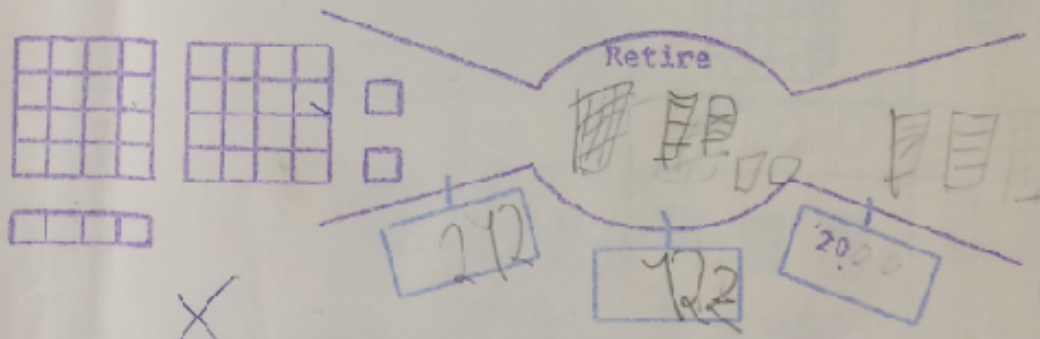

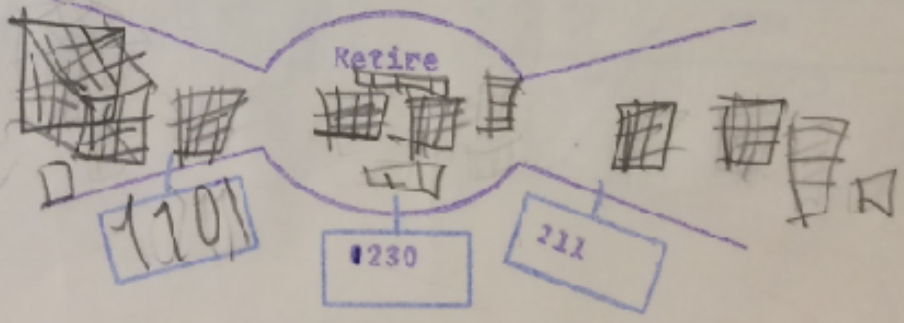

. Observe estas máquinas.
. Descubra as saídas.
. Coloque os códigos.
. Desenhe o material correspondente a cada código.

BASE - 4

Entrada | Saída

122

23